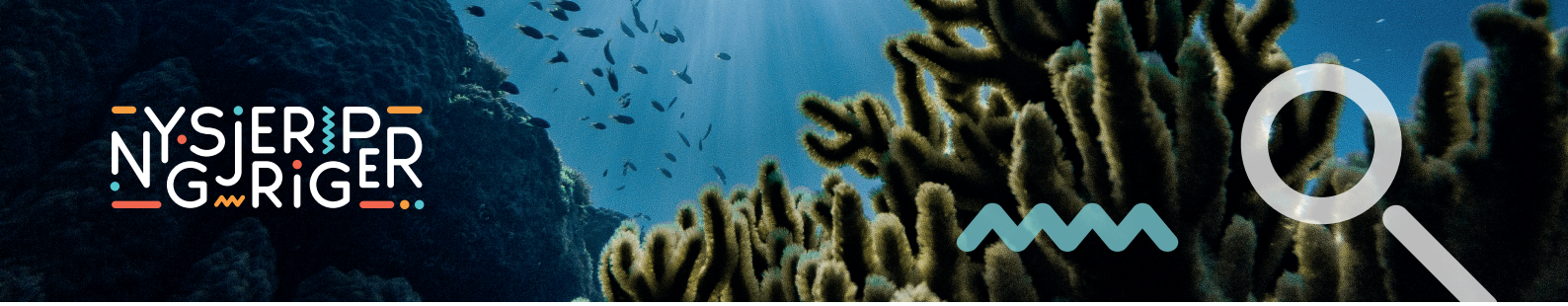

Sudoku

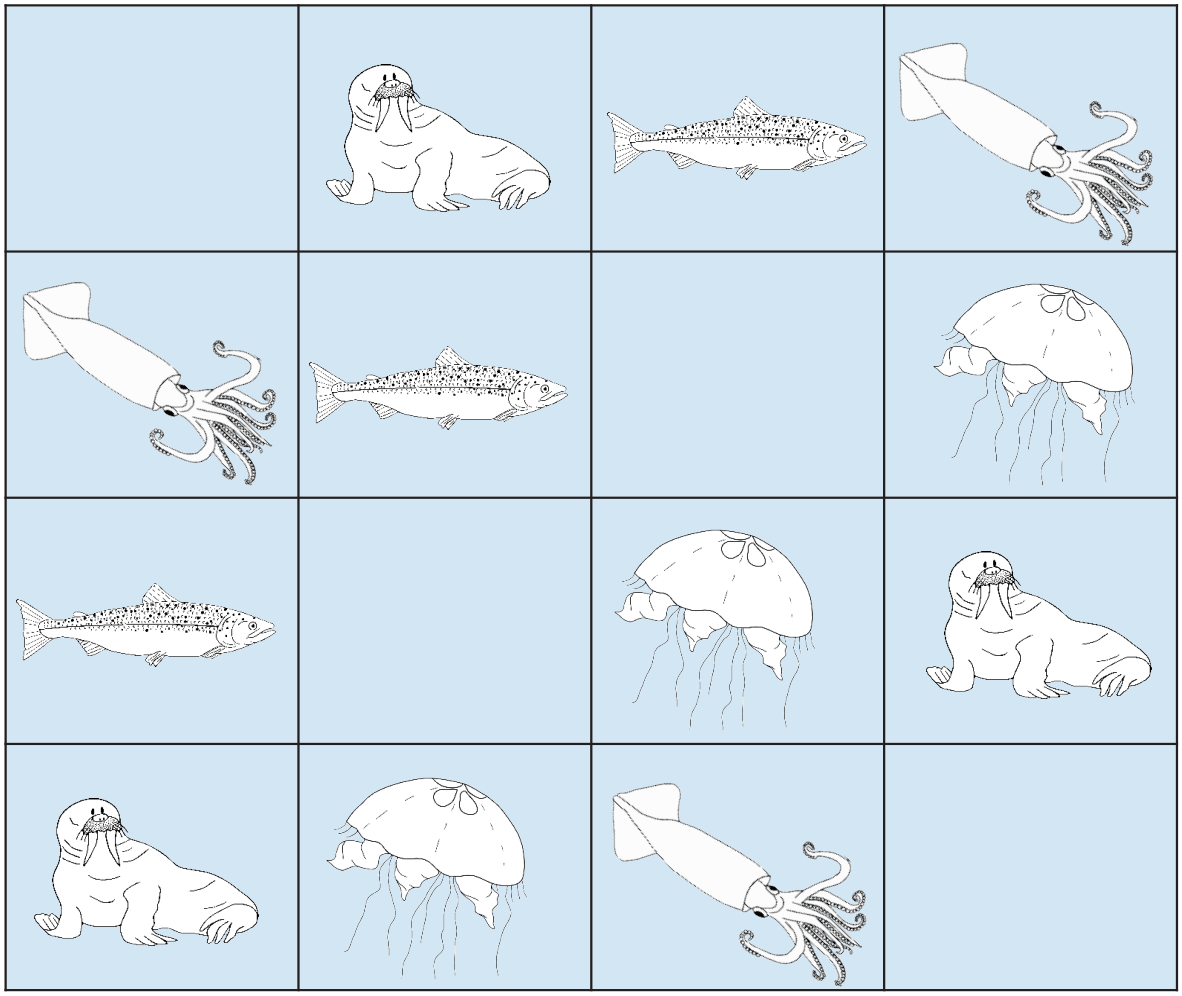

Illustrasjoner Gro Wollebæk

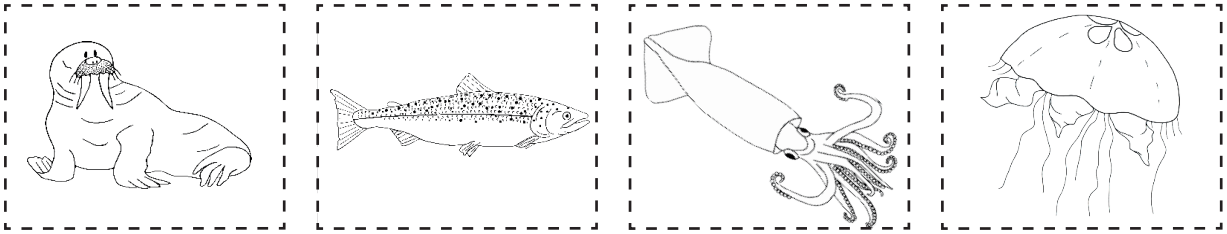

Klipp ut desse 4 brikkene og sett dei på rett plass i rutenettet over.
Hugs at du ikkje skal ha same figur i same rad vassrett eller loddrett. Lykke til!

Forskingsrådet

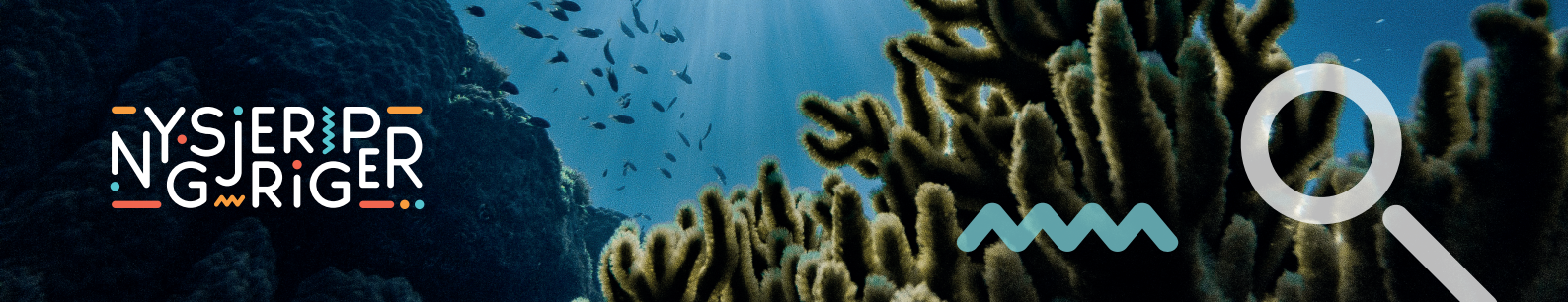

Sudoku

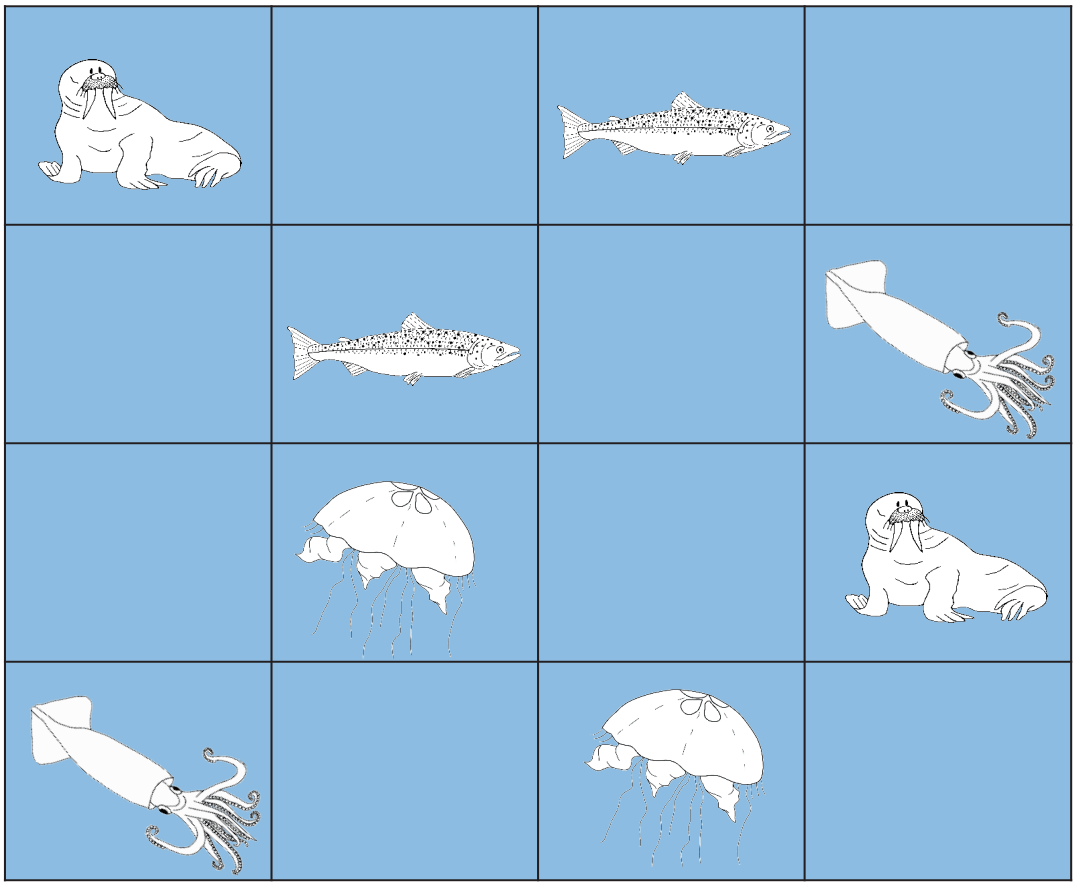

Illustrasjoner Gro Wollebæk

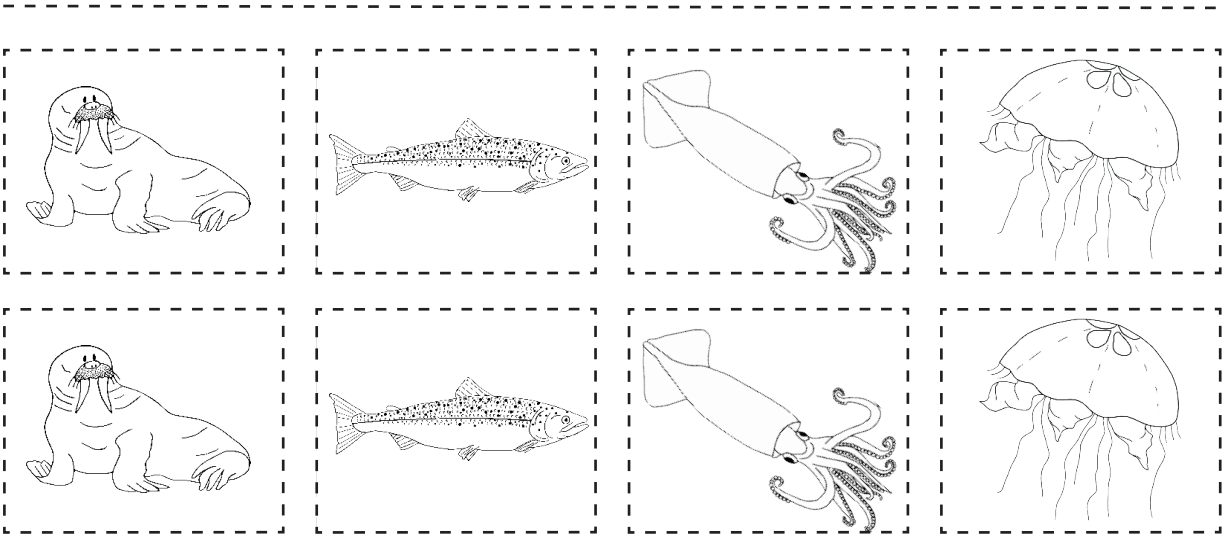

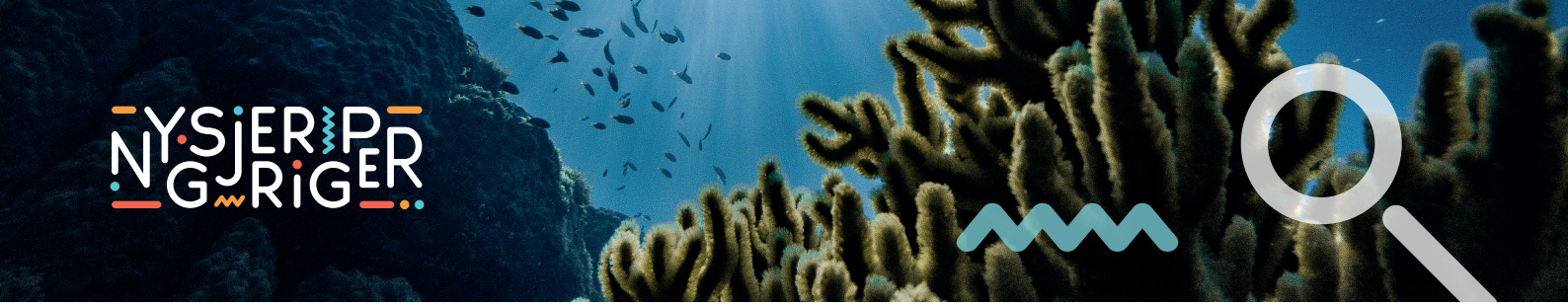

Klipp ut desse 8 brikkene og sett dei på rett plass i rutenettet over. Hugs at du ikkje skal ha same figur i same rad vassrett eller loddrett. Lykke til!

Sudoku

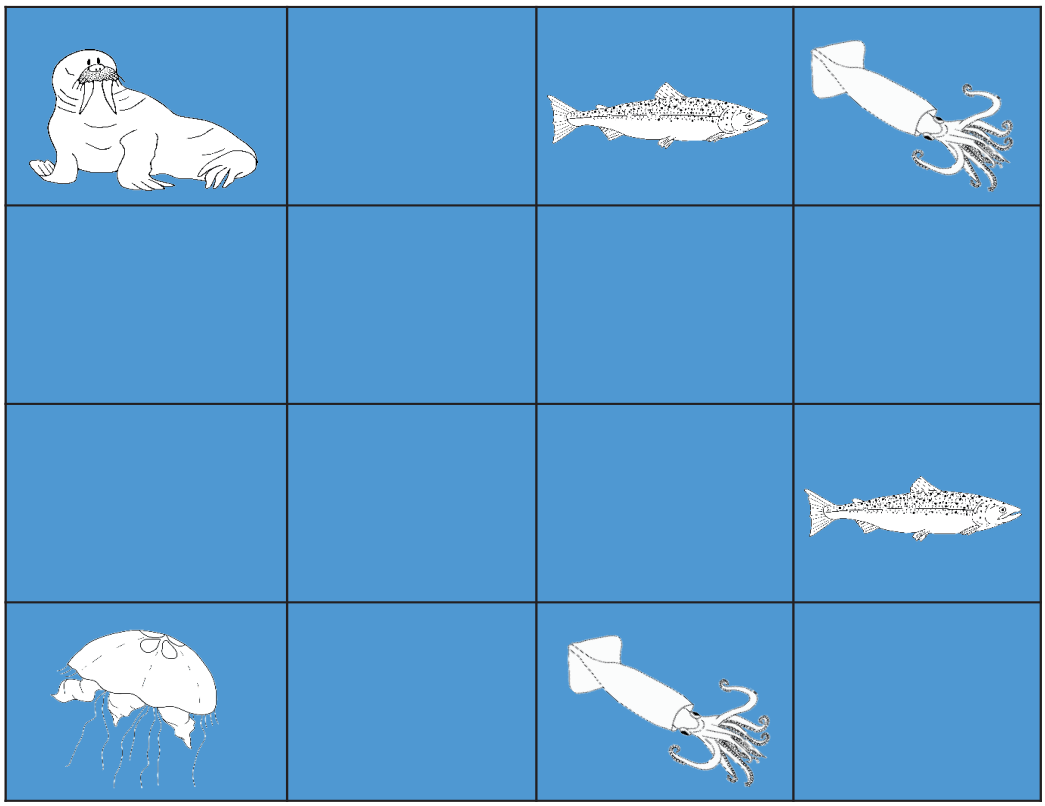

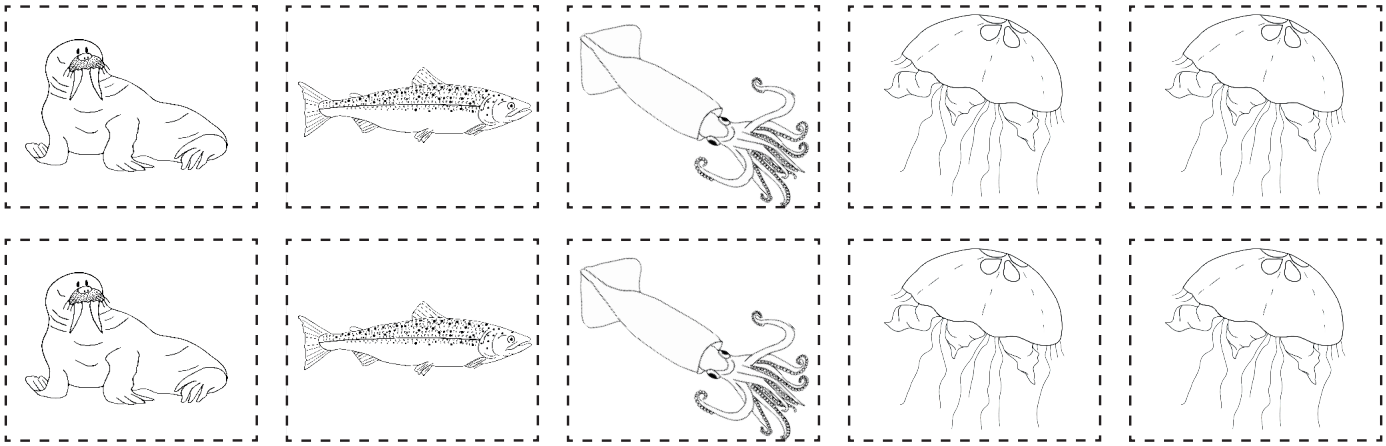

Klipp ut desse 10 brikkene og sett dei på rett plass i rutenettet over. Hugs at du ikkje skal ha same figur i same rad vassrett eller loddrett. Lykke til!

Ei kan telje

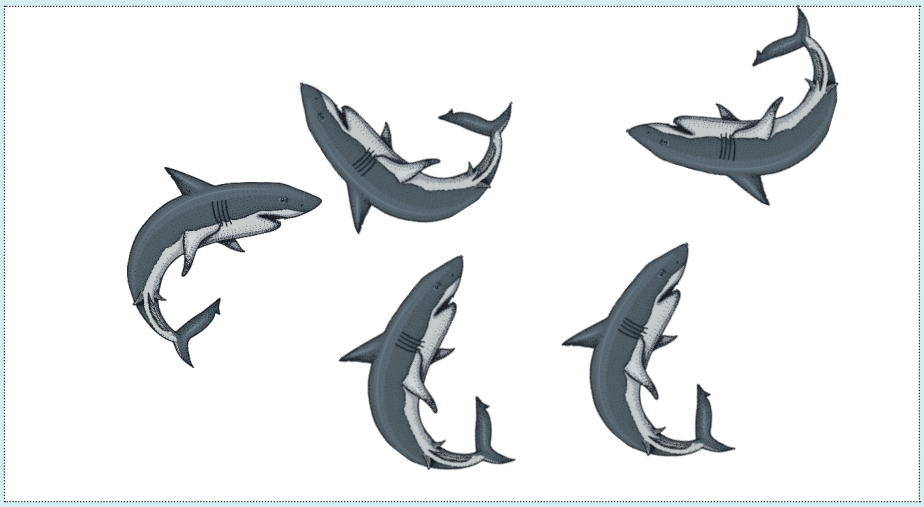

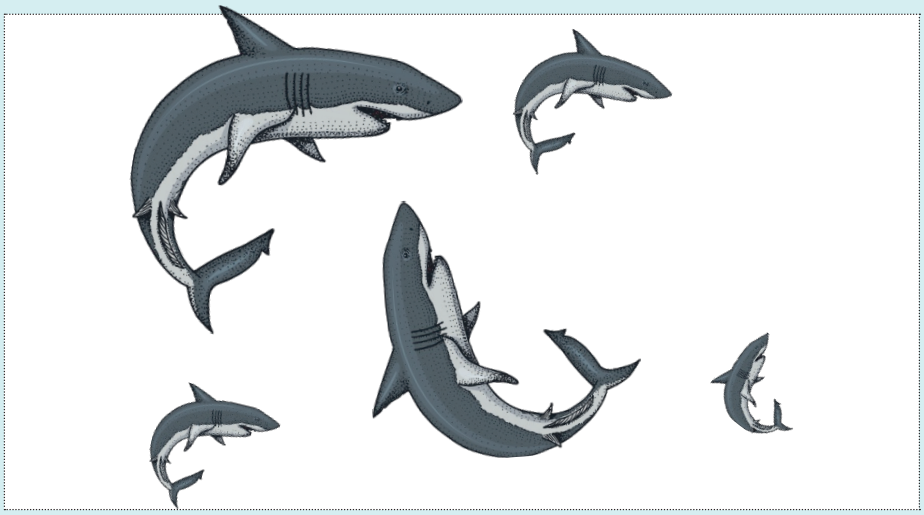

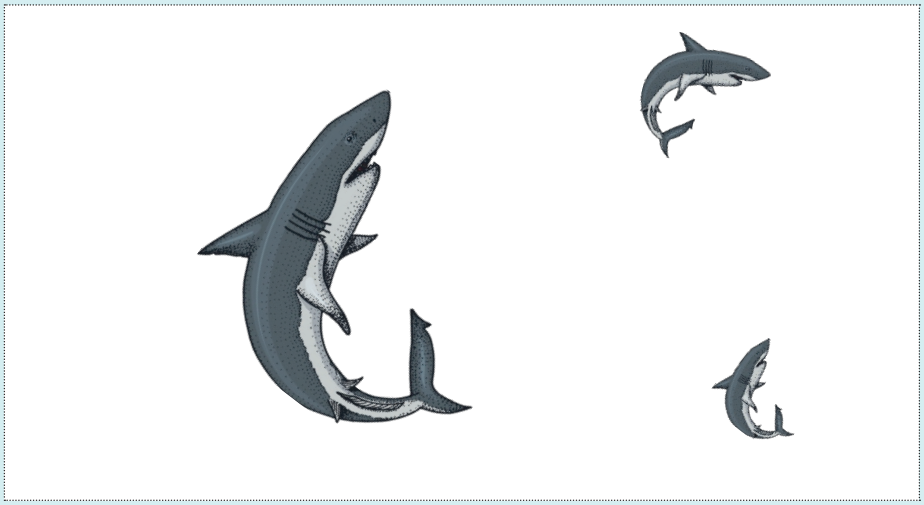

Illustrasjon shutterstock

Ei kan telje

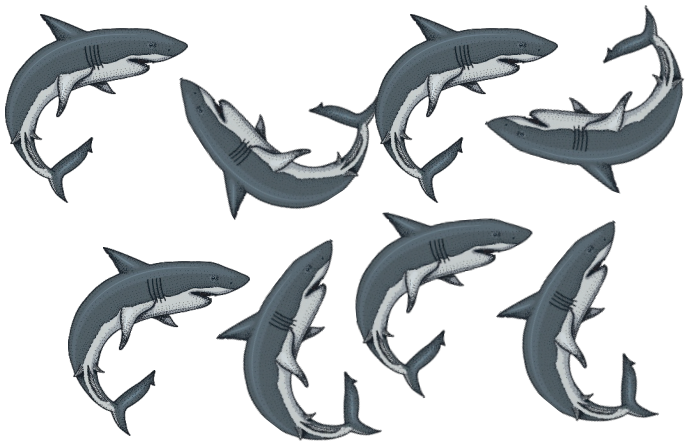

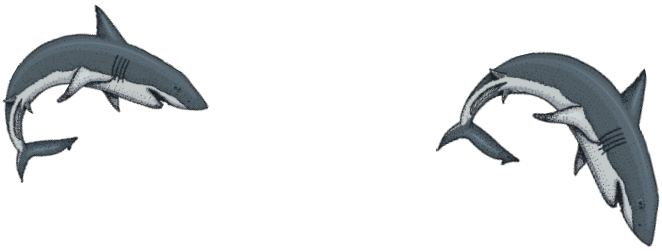

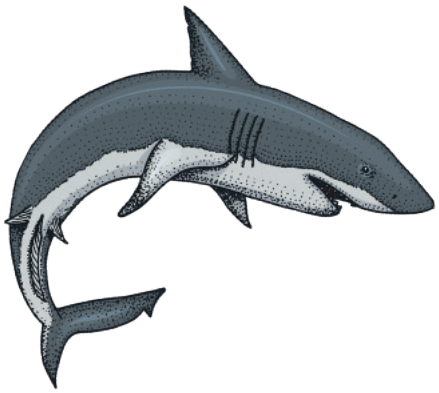

Illustrasjon shutterstock

Ei kan telje

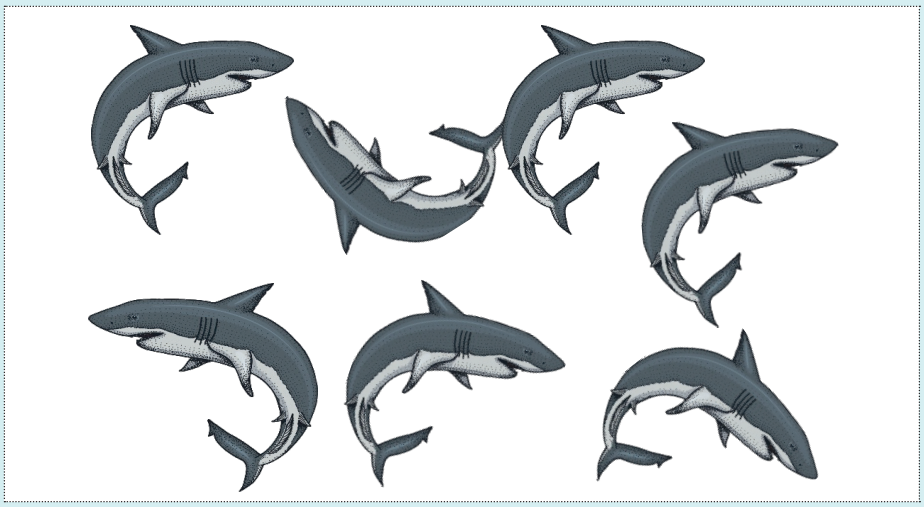

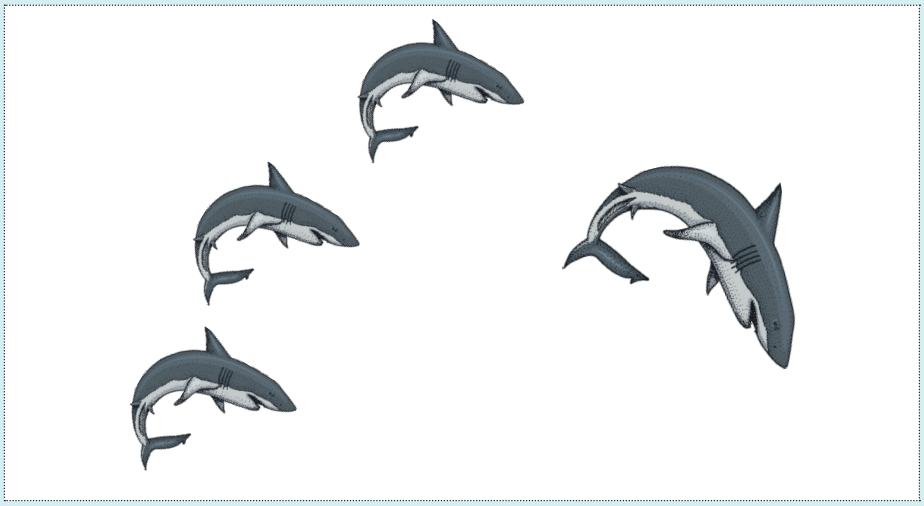

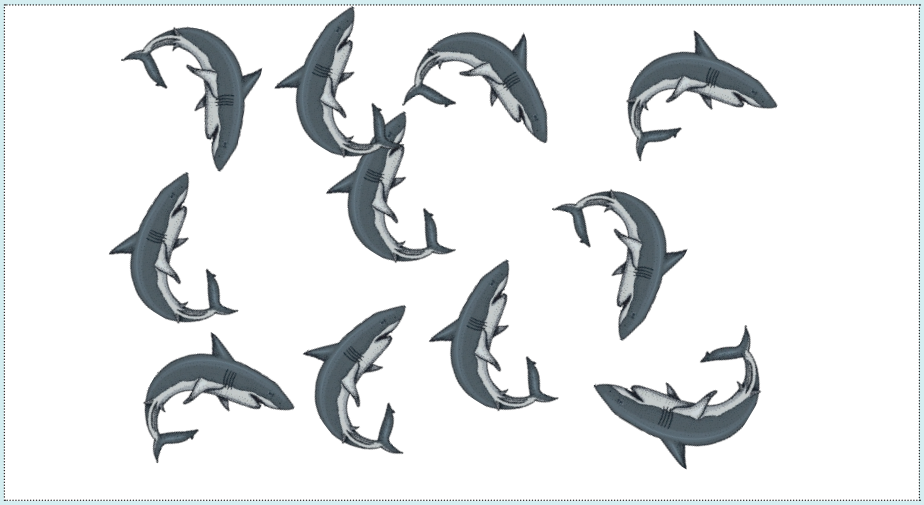

Illustrasjon shutterstock

Ei kan telje

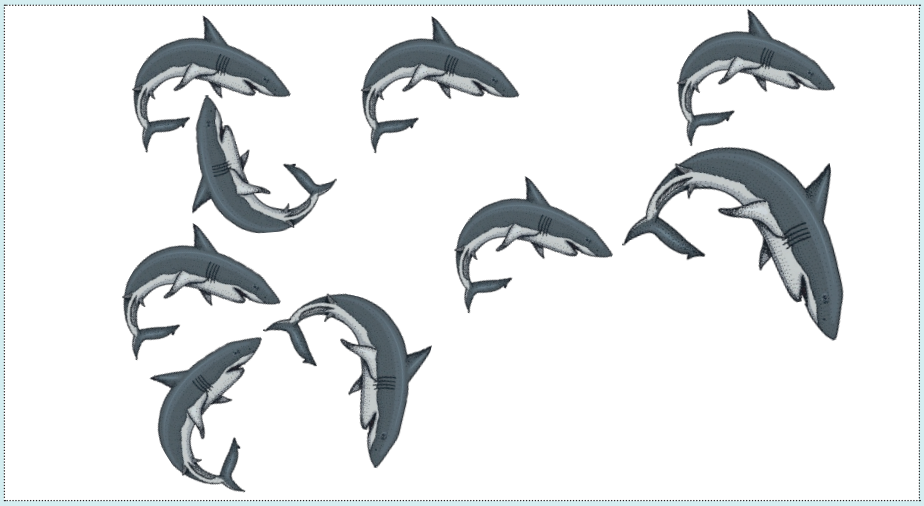

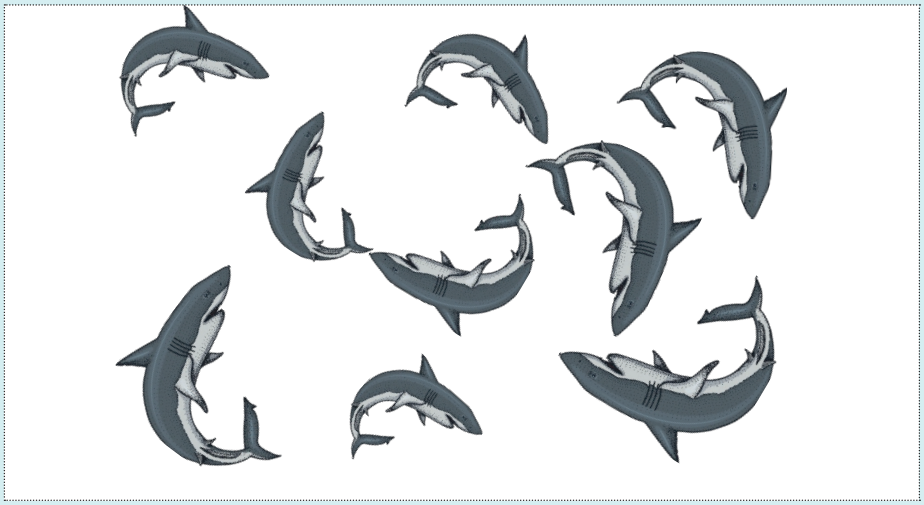

Illustrasjon shutterstock

Forskingsrådet

Ei kan telje

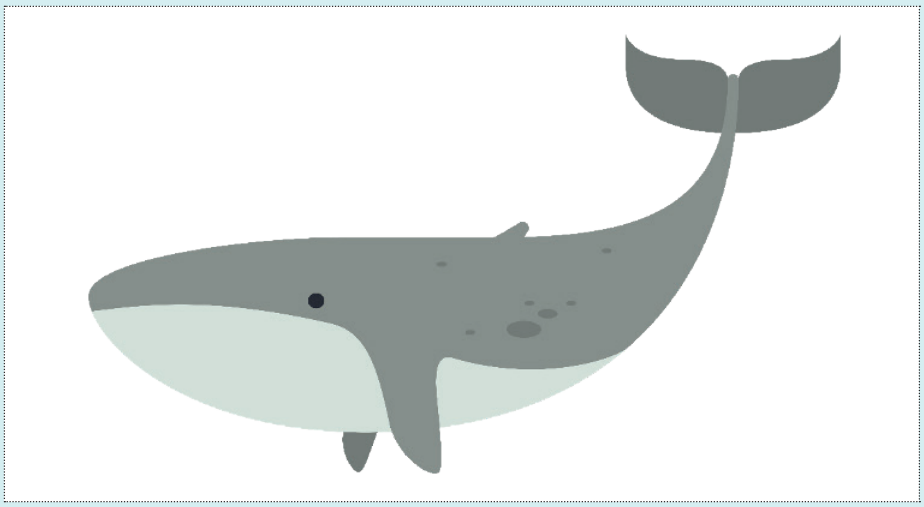

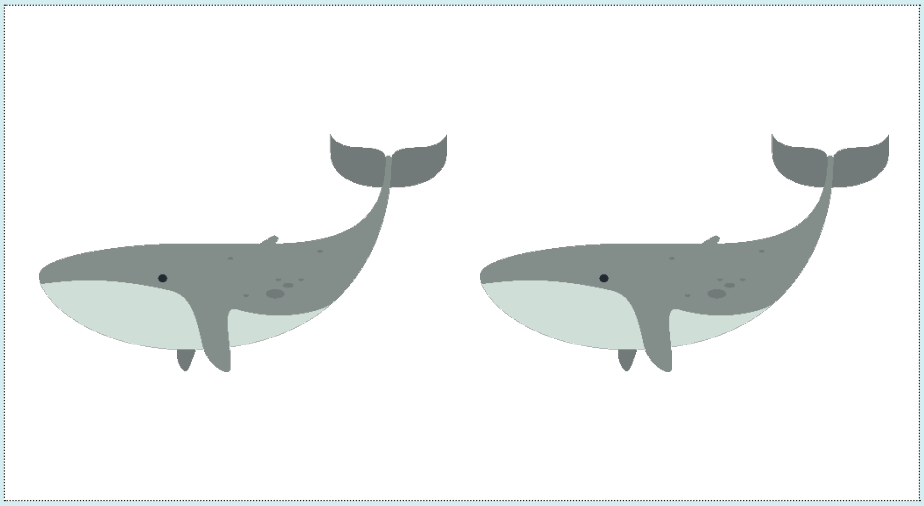

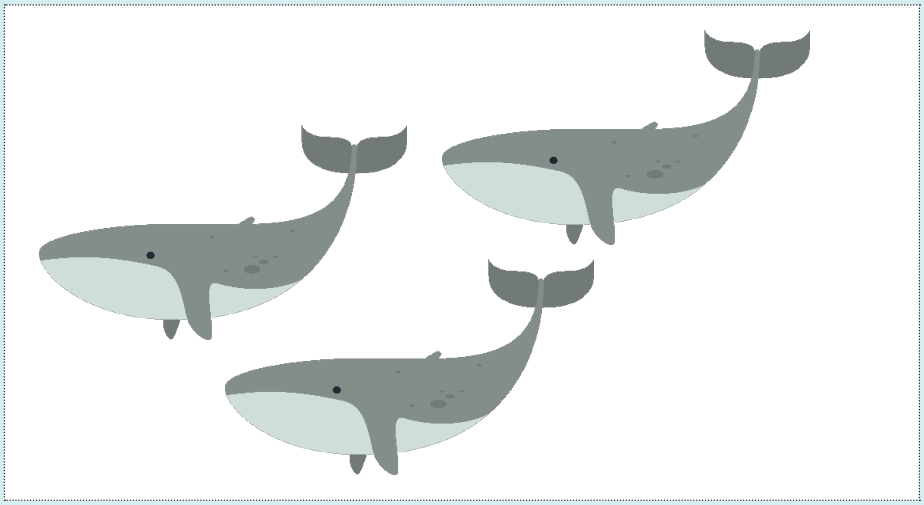

Illustrasjon shutterstock

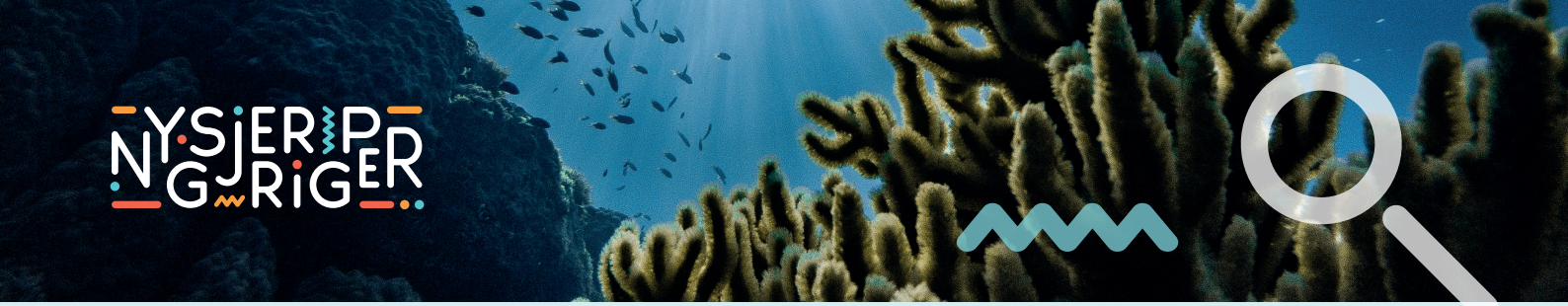

Eg kan telje

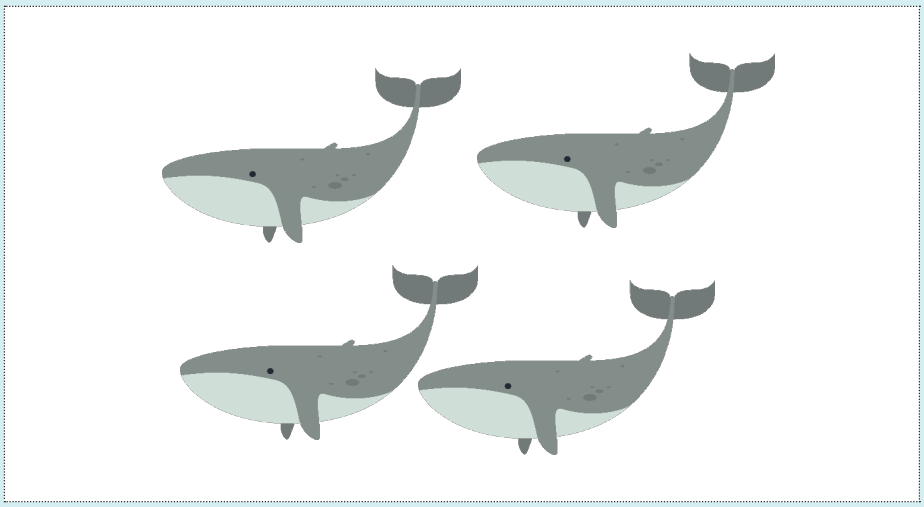

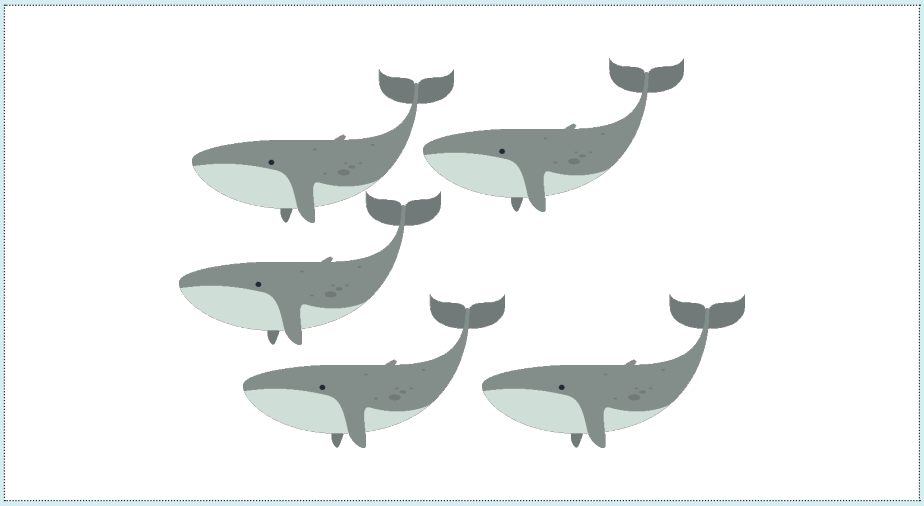

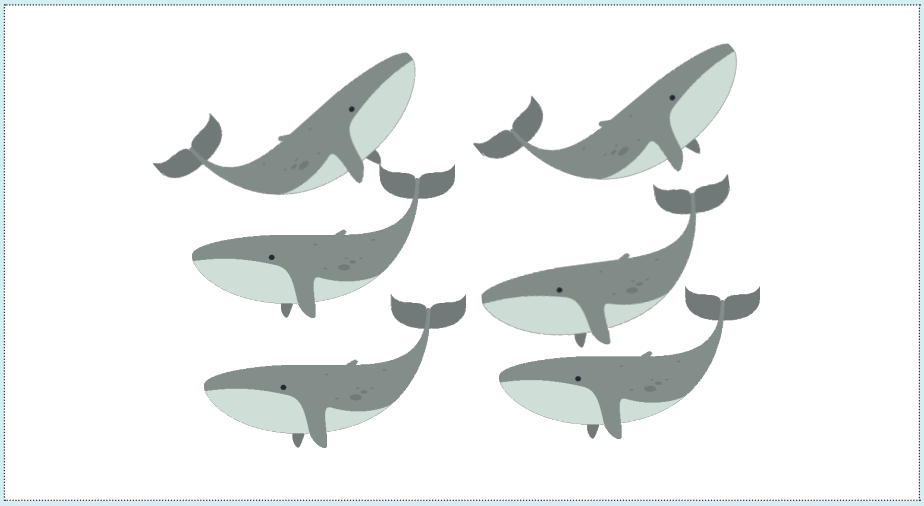

Illustrasjon shutterstock

Forskingsrådet

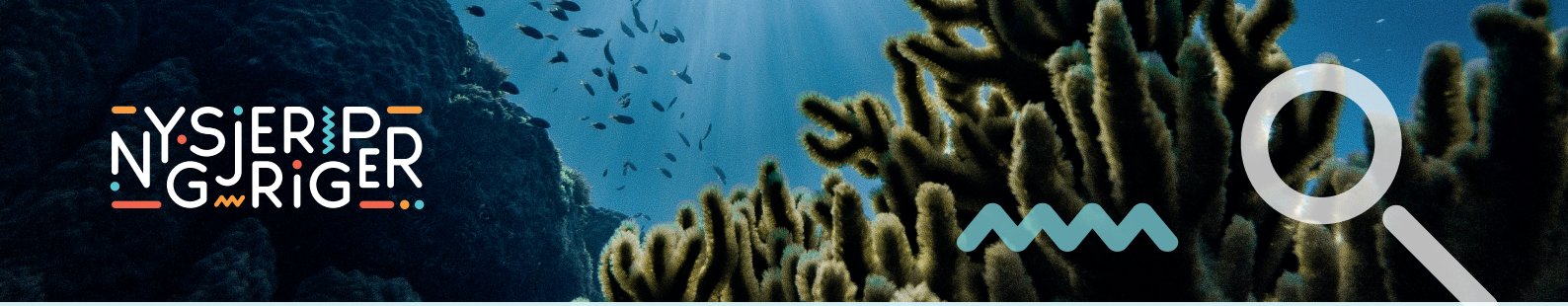

Eg kan telje

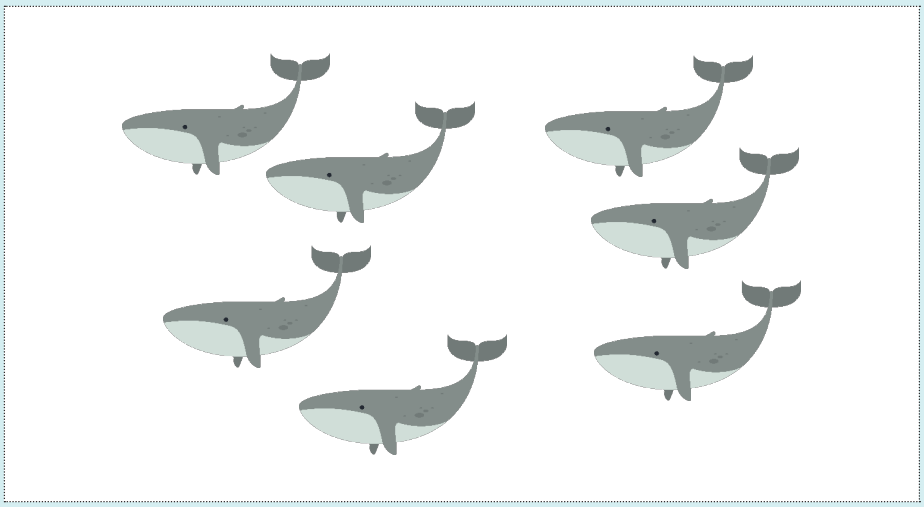

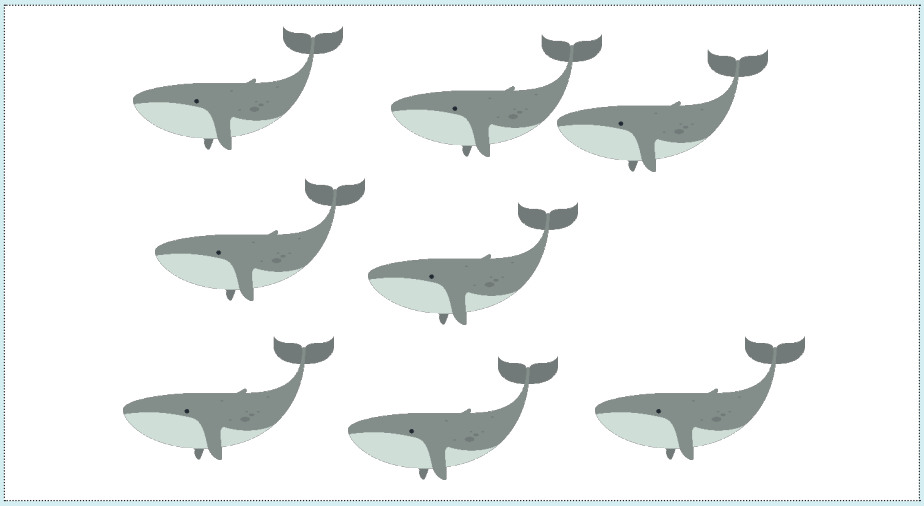

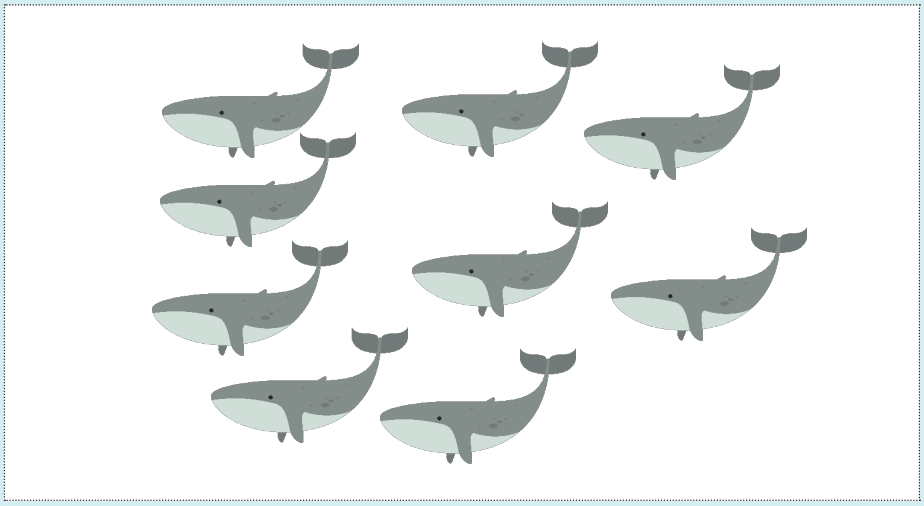

Illustrasjon shutterstock

Forskingsrådet

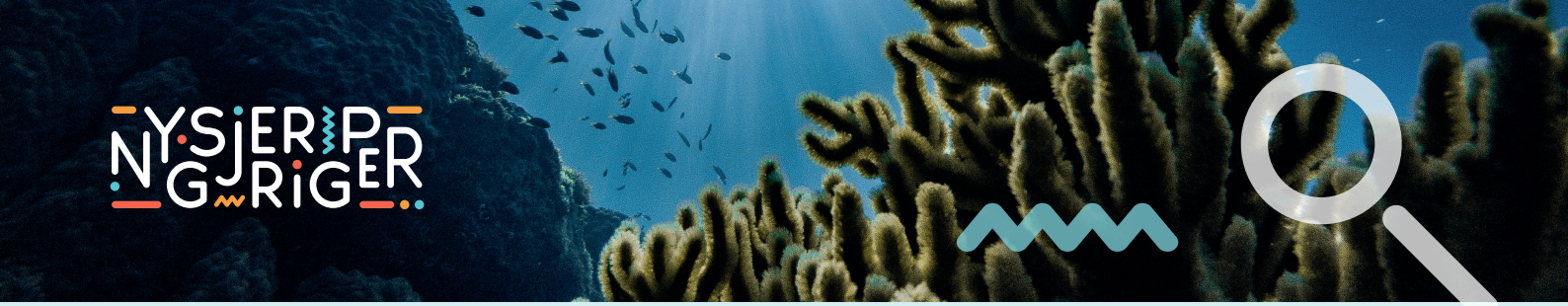

Ei kan telje

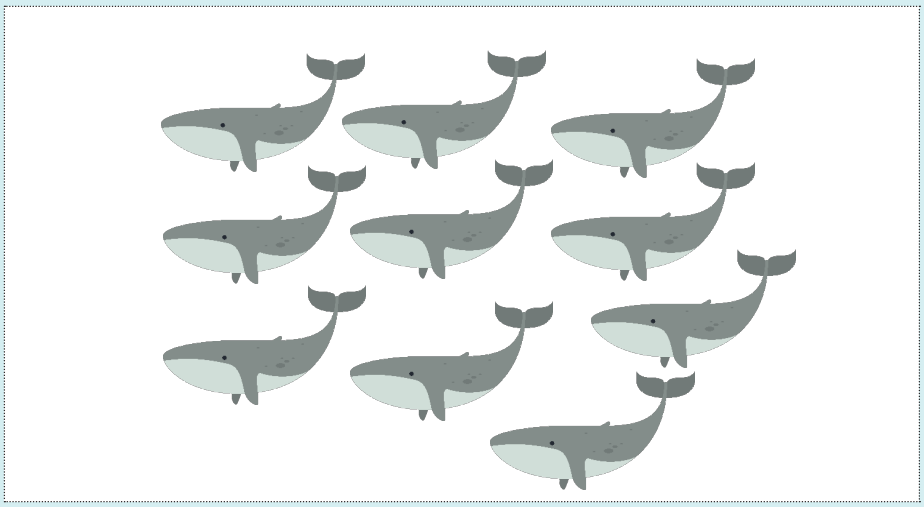

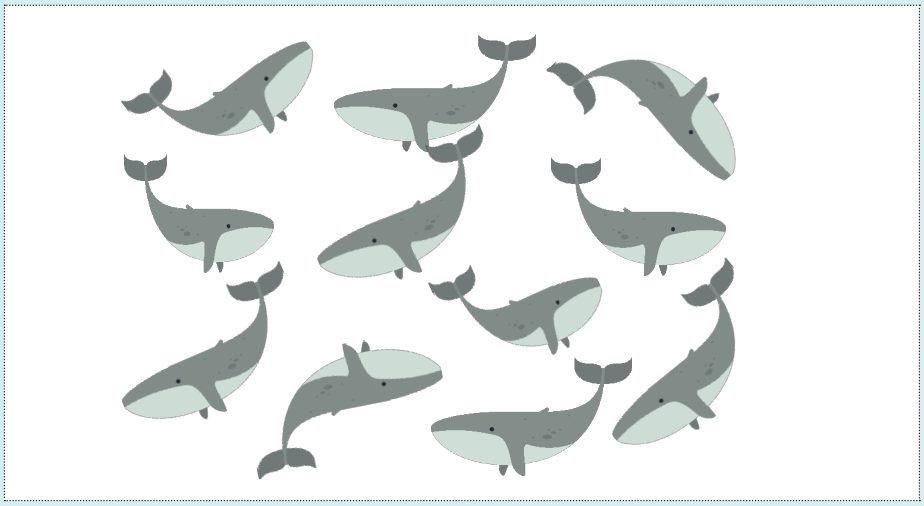

Illustrasjon shutterstock

Forskingsrådet

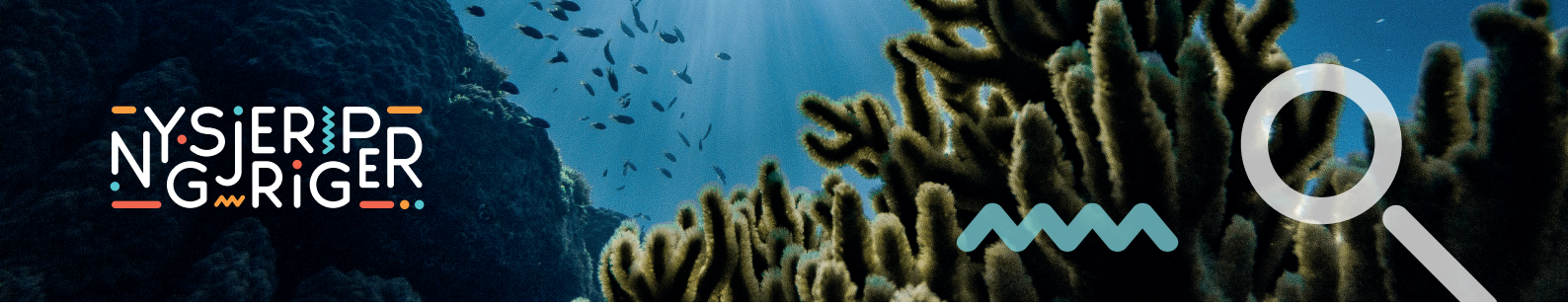

Kva for nokre tal skjuler seg bak figurane?

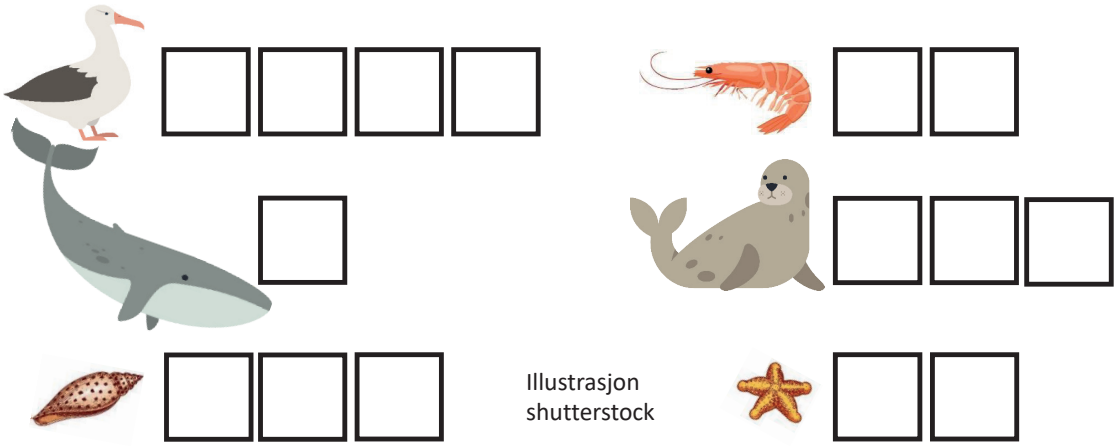

		3	4	5	6	7	8		
11	12	13	14	15		17	18		
21	22	23	24	25	26	27	28	29	30
31		33	34	35	36	37	38		40
41	42	43	44		46	47	48	49	50
51	52	53	54	55		57	58	59	60
	62	63	64			67	68	69	70
71	72	73	74	75	76	77	78	79	80
81		83	84	85	86	87	88	89	90
91	92	93	94	95	96	97	98	99	100

Gro Wollebæk

Illustrasjon shutterstock

Forskingsrådet

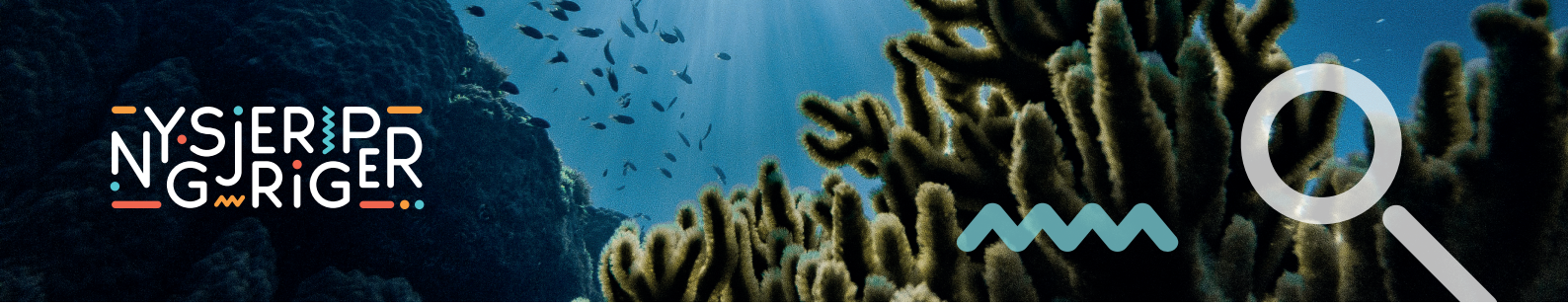

Kva for eit tal manglar?

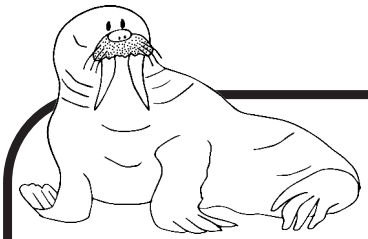

1 + ☐ = 4

2 + ☐ = 6

3 + ☐ = 8

☐ + 2 = 5

☐ + 4 = 7

5 + ☐ = 6

☐ + 3 = 9

5 + ☐ = 10

Gro wollebæk

6 + ☐ = 8

2 + ☐ = 6

5 + ☐ = 5

1 + ☐ = 6

4 + ☐ = 6

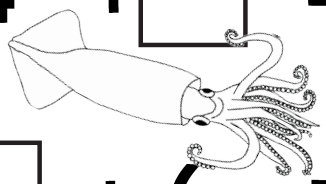

☐ + 6 = 7

☐ + 4 = 8

5 + ☐ = 9

☐ + 3 = 4

6 + ☐ = 10

Gro wollebæk

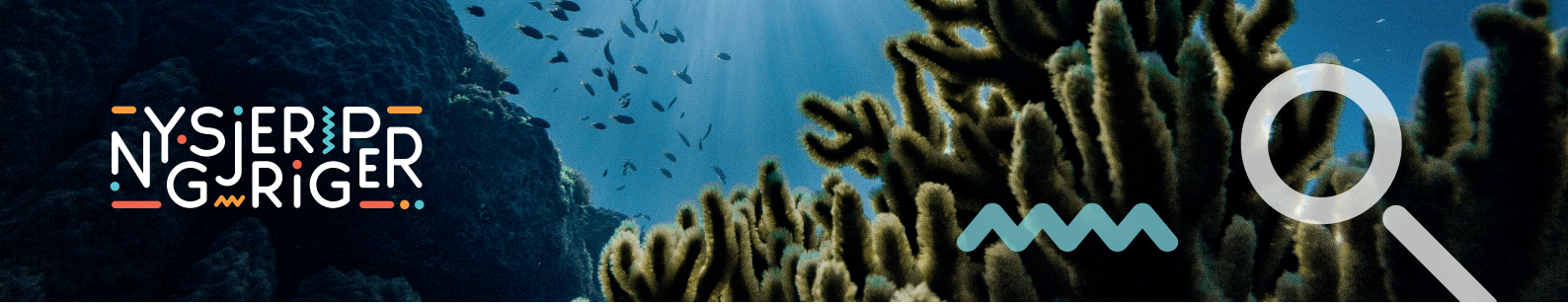

Kva for eit tal manglar?

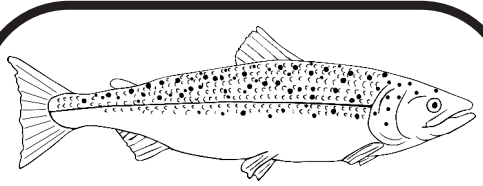

3 + ☐ = 7

4 + ☐ = 8

5 + ☐ = 9

☐ + 3 = 10

☐ + 2 = 7

6 + ☐ = 6

☐ + 2 = 9

5 + ☐ = 8

Gro wollebæk

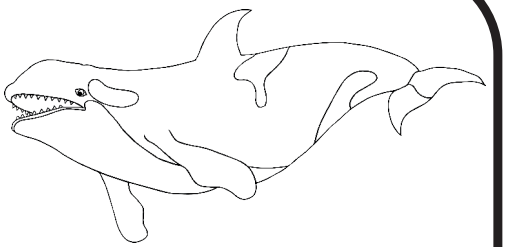

2 + ☐ = 7

5 + ☐ = 8

4 + ☐ = 9

☐ + 6 = 6

☐ + 4 = 7

8 + ☐ = 9

☐ + 3 = 7

4 + ☐ = 10

Gro wollebæk

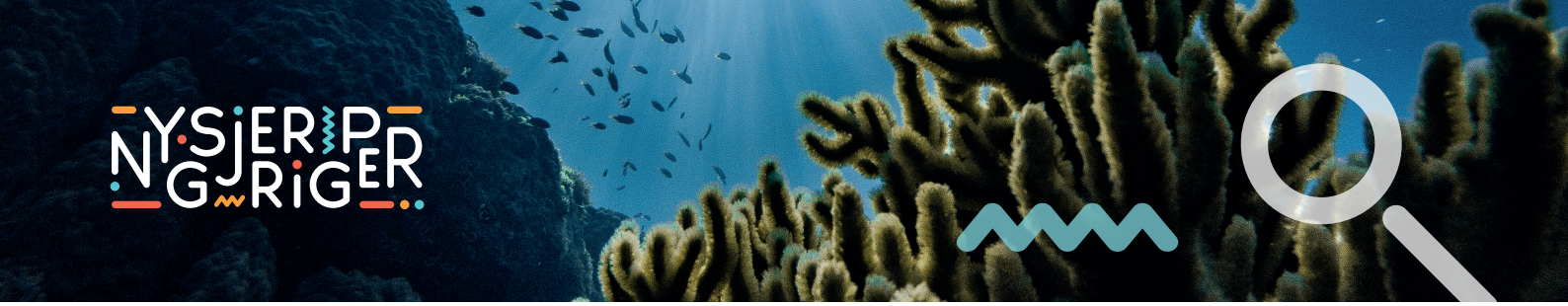

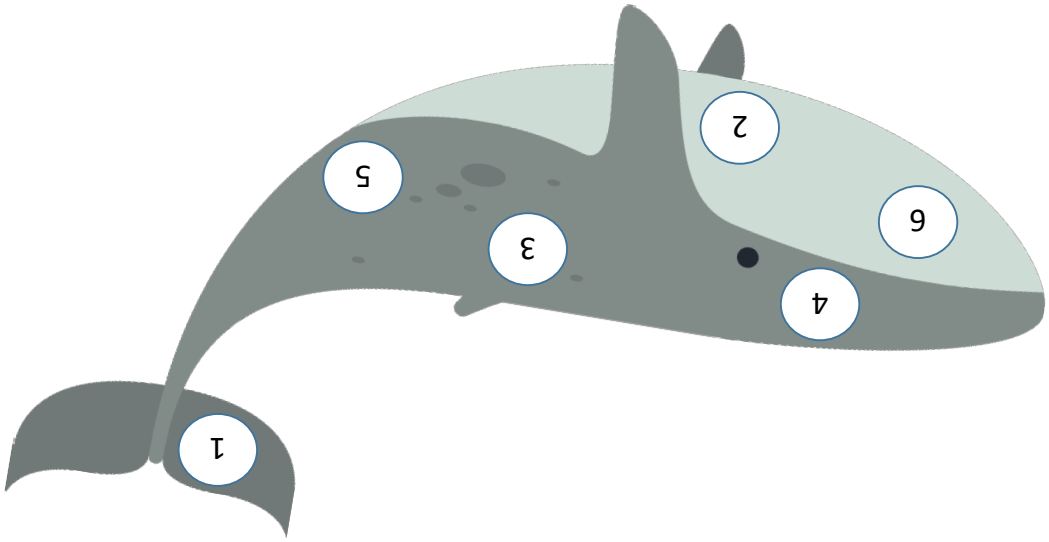

Kven blir først ferdig?

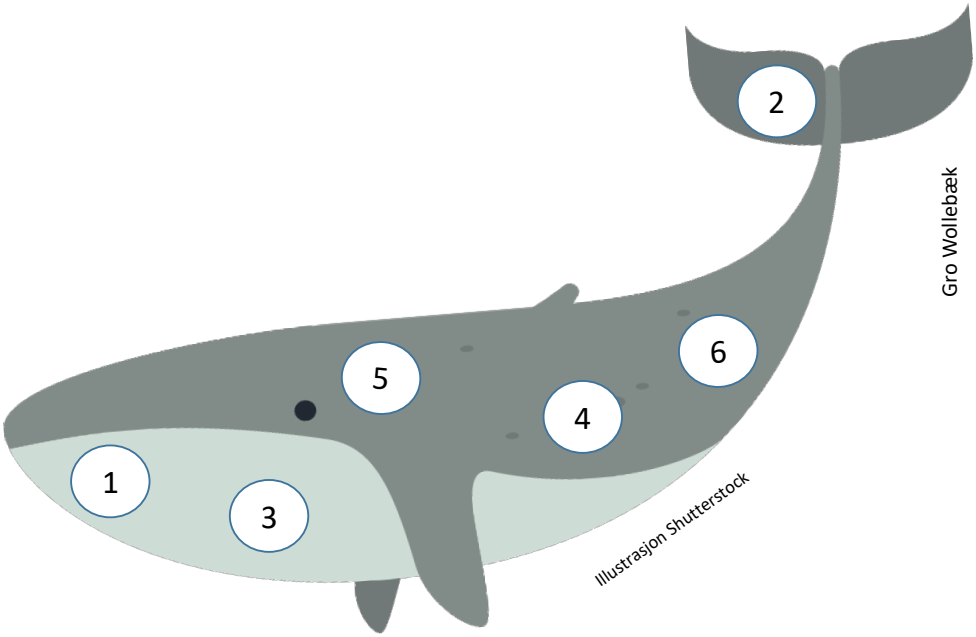

2 elevar spelar saman.
Kvar elev rullar ein terning annankvar gong.
Fargelegg talet du får.
Kven får fargelagt alle tala på kvalen sin først?

Illustrasjon Shutterstock

Gro Wollebæk

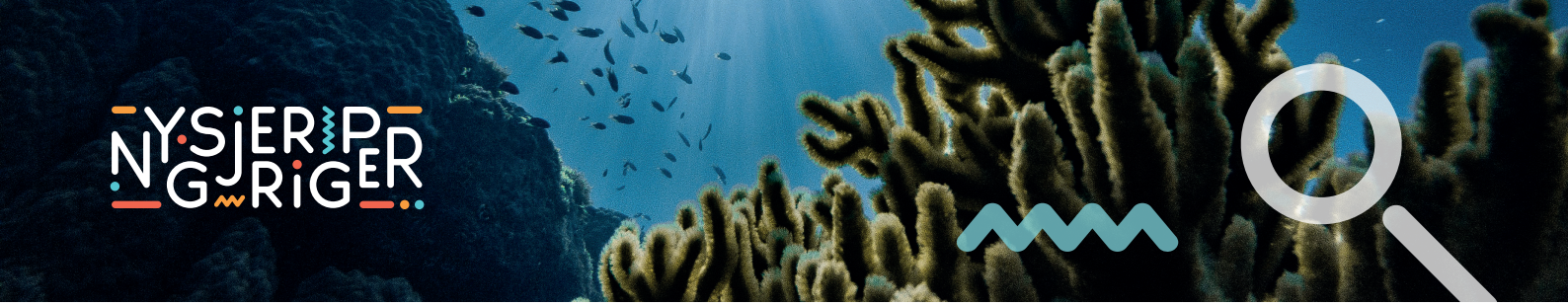

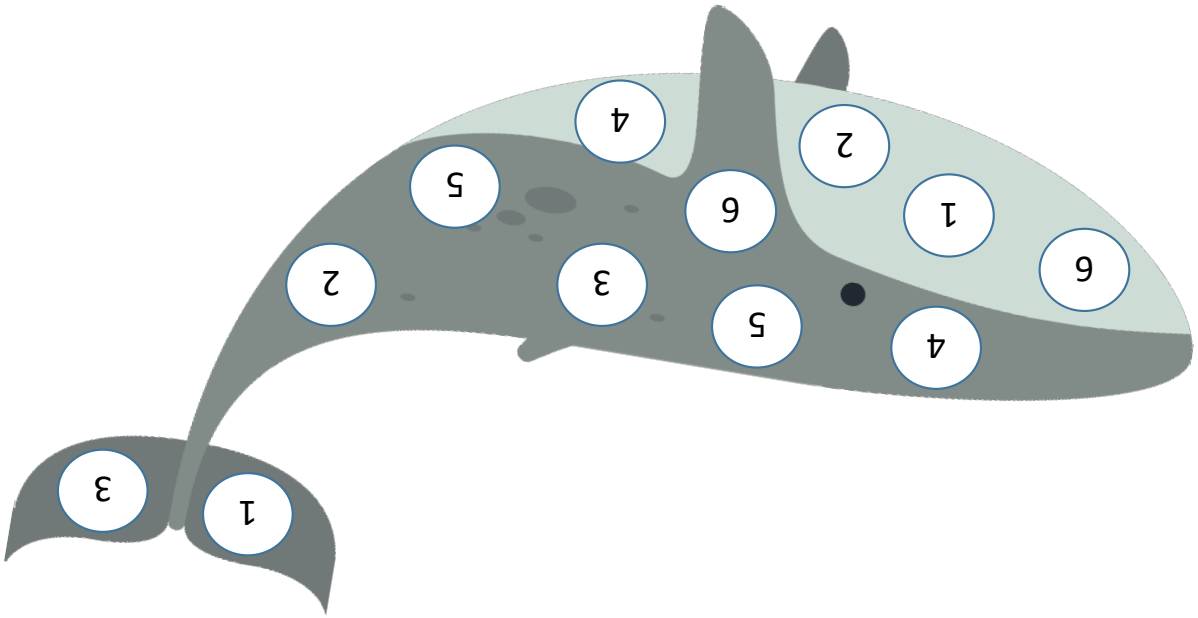

Kven blir først ferdig?

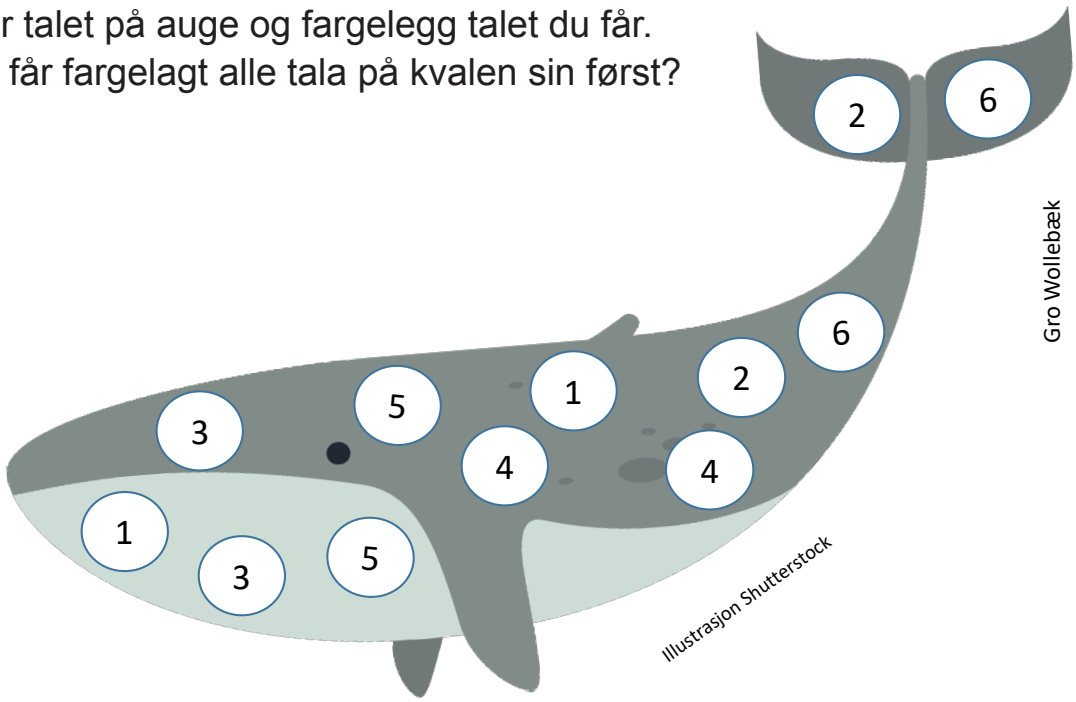

2 elevar spelar saman.
Kvar spelar kastar 2 terningar samtidig, annankvar gong.
Adder talet på auge og fargelegg talet du får.
Kven får fargelagt alle tala på kvalen sin først?

Gro Wollebæk

Illustrasjon Shutterstock

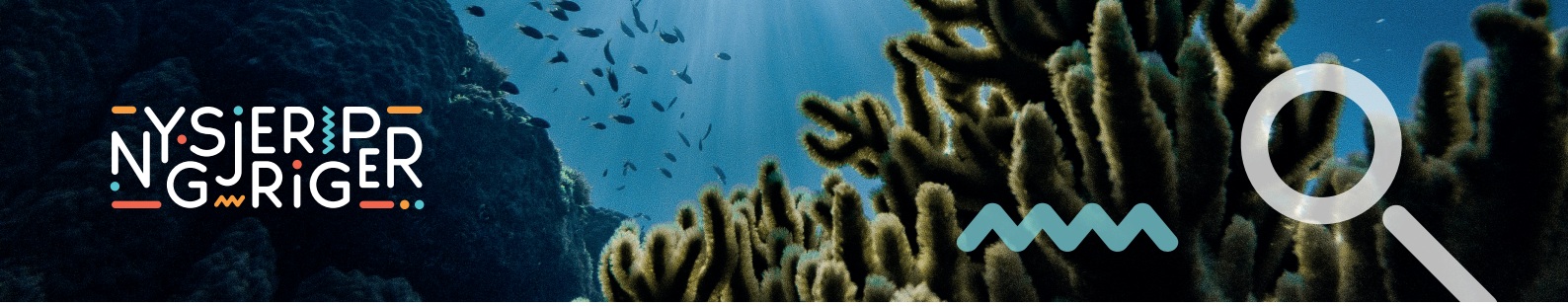

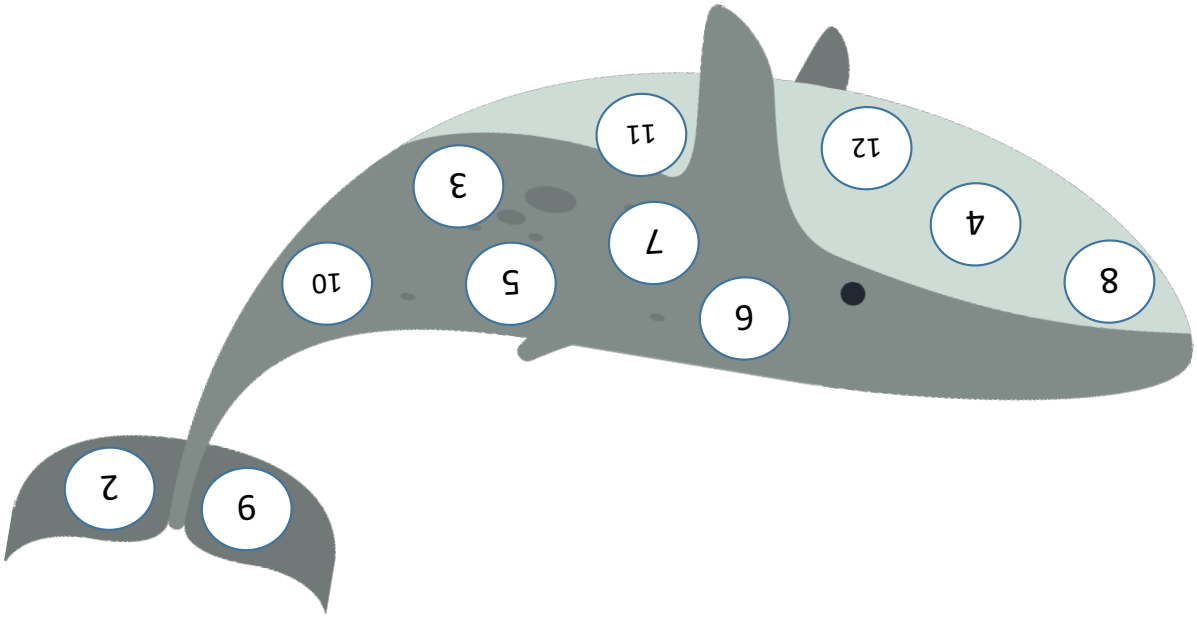

Kven blir først ferdig?

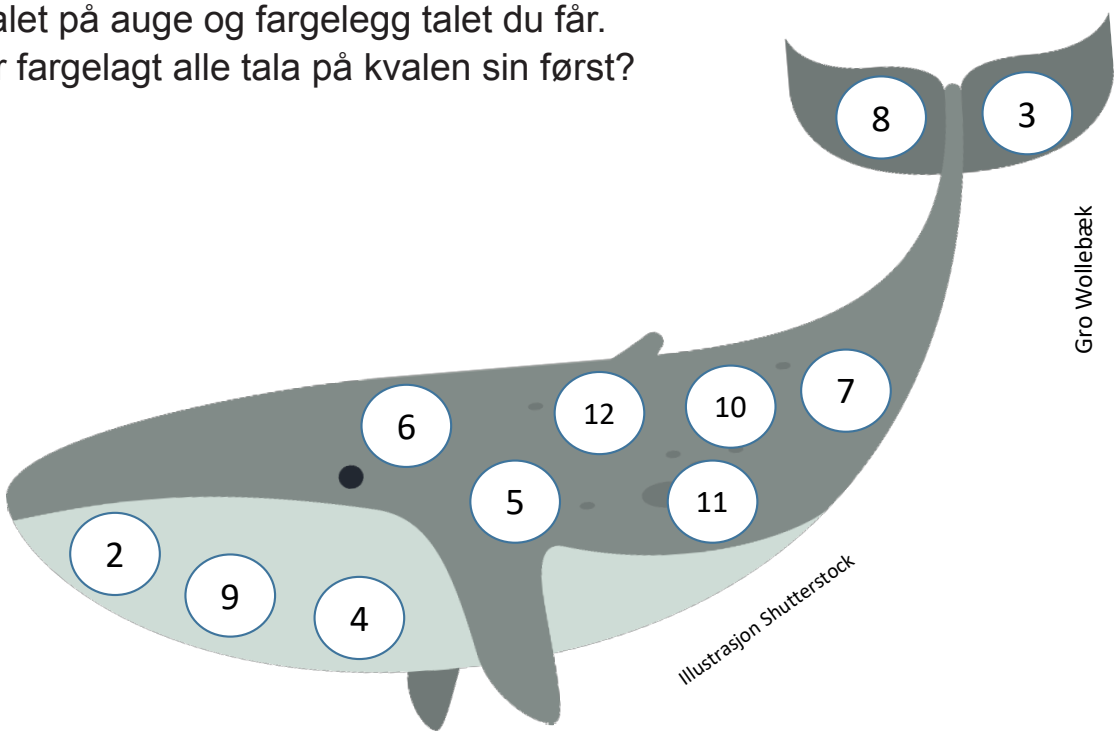

2 elevar spelar saman.
Kvar spelar kastar 2 terningar samtidig, annankvar gong.
Adder talet på auge og fargelegg talet du får.
Kven får fargelagt alle tala på kvalen sin først?

Gro Wollebæk

Illustrasjon Shutterstock

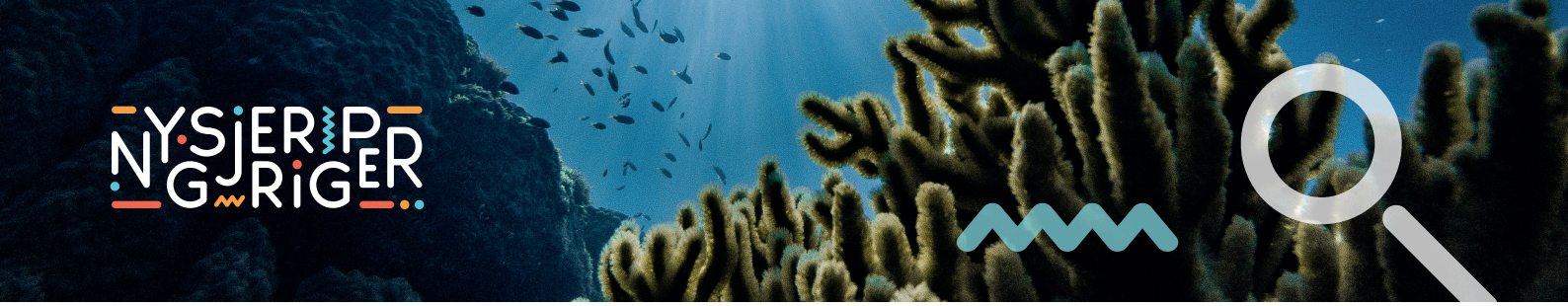

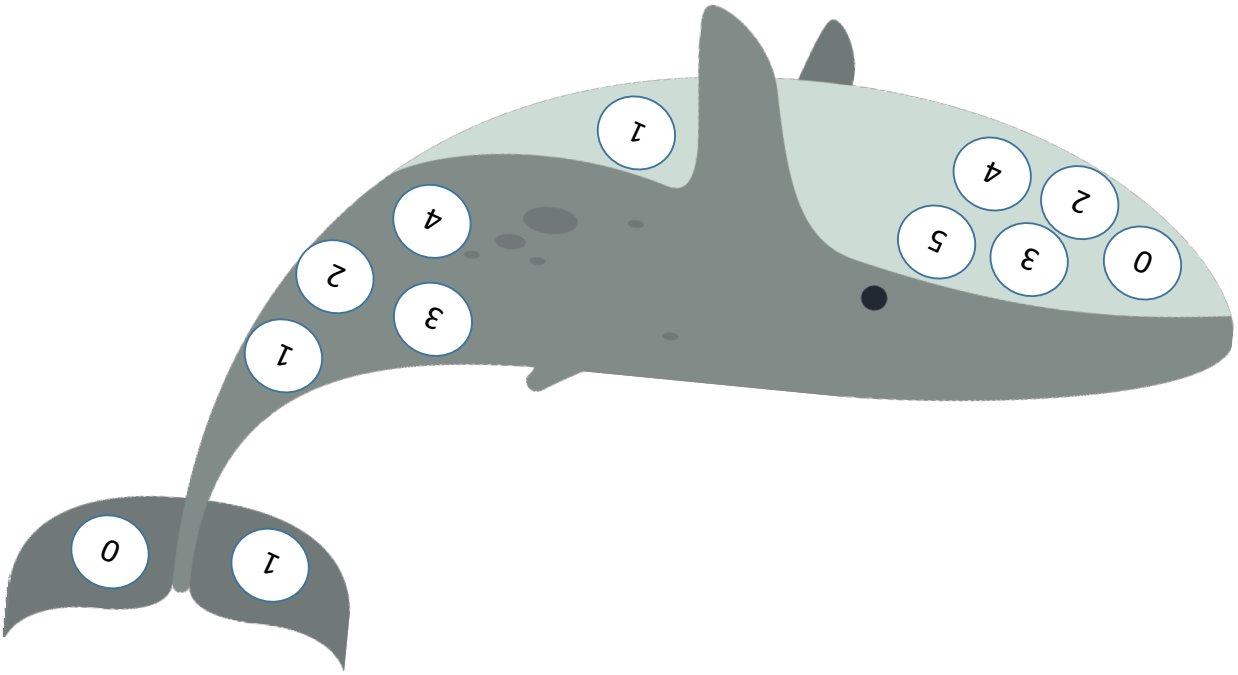

Kven blir først ferdig?

2 elevar spelar saman.
Spelar nr. 1 kaster to terningar samtidig,
Subtraher høgast talet på auge med minst talet på auge og fargelegg talet du får.
Spelar nr. 2 gjer så det same.
Kven får fargelagt alle tala på kvalen sin først?

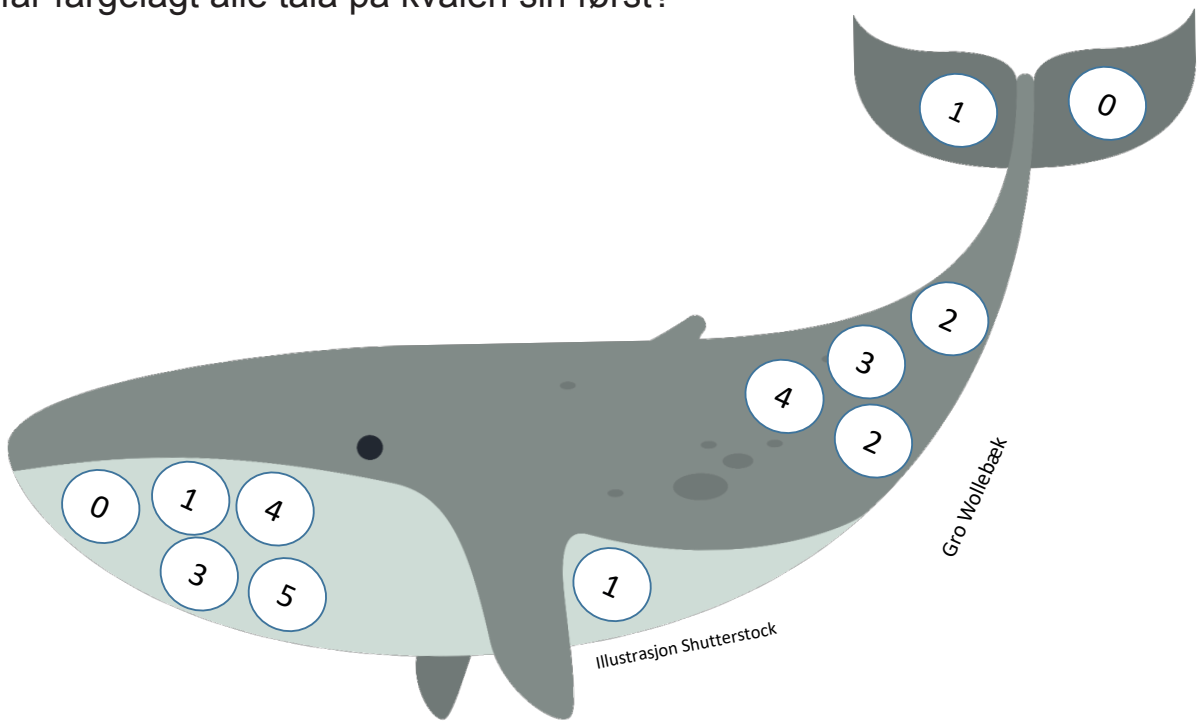

Nysgjerrigper – Forskningsdagene 2022

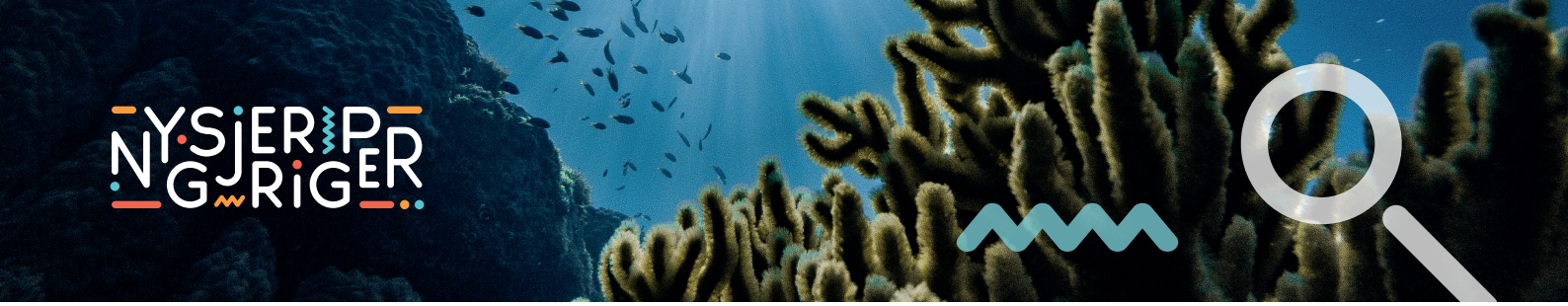

Kva er talet?

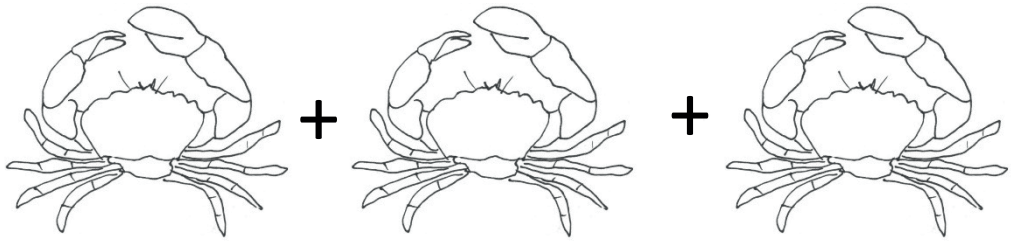

= 42

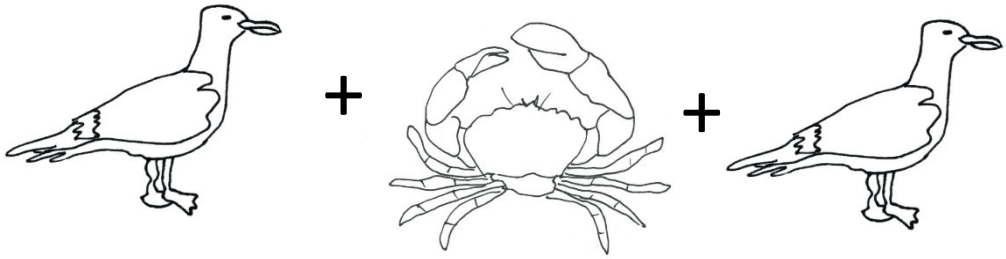

= 28

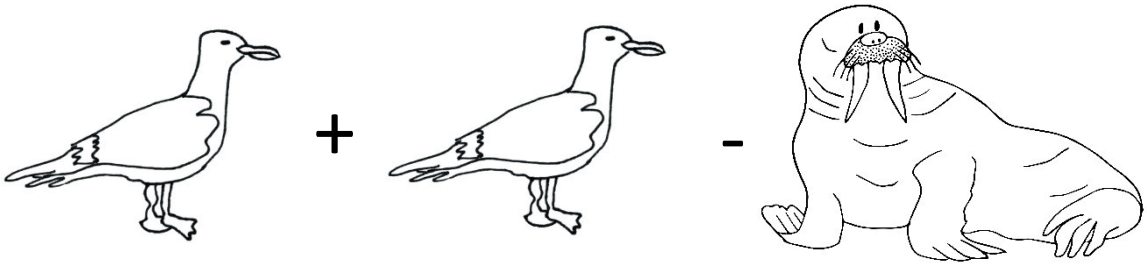

= 8

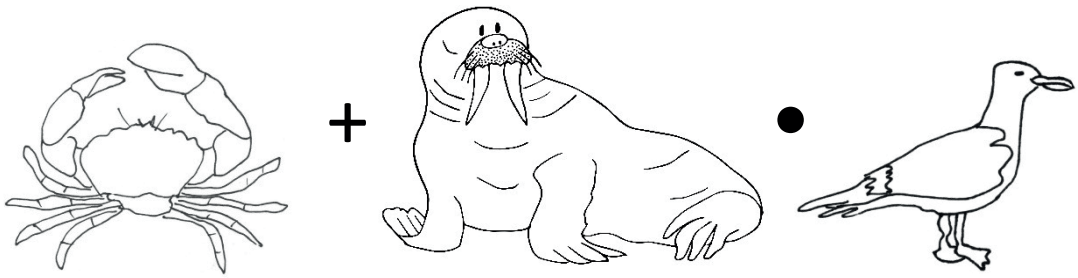

= ?

Forskingsrådet

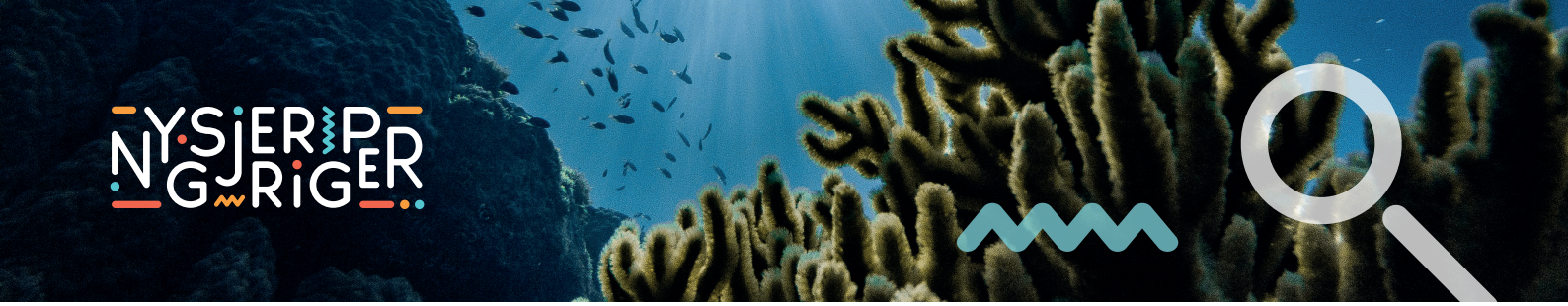

Kva er talet?

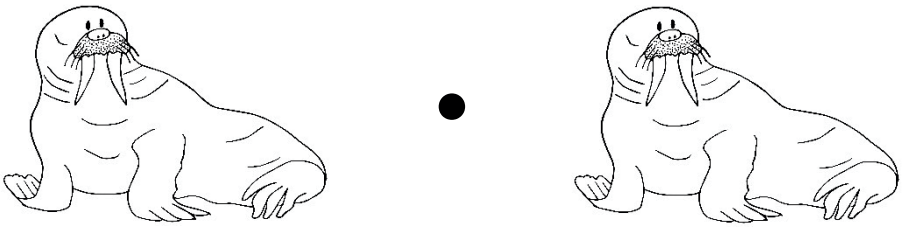

• = 64

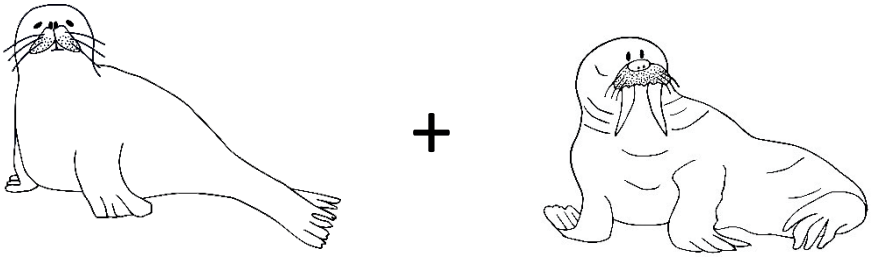

+ = 29

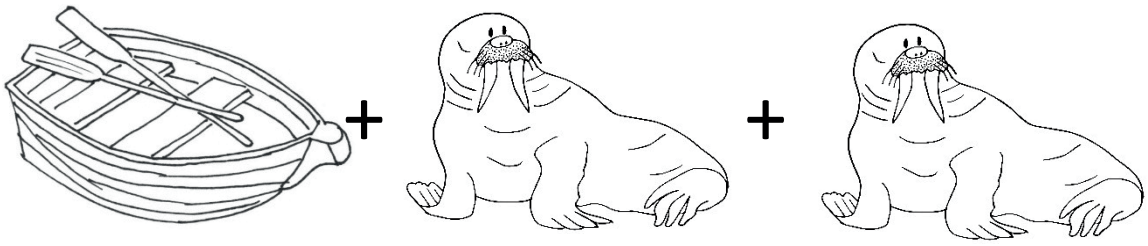

+ + = 40

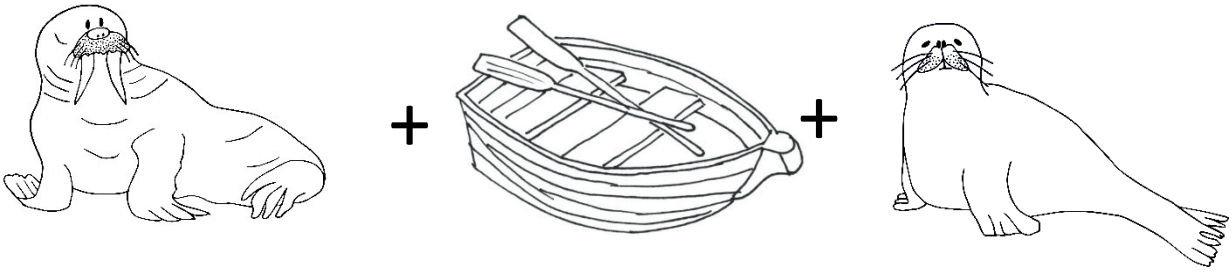

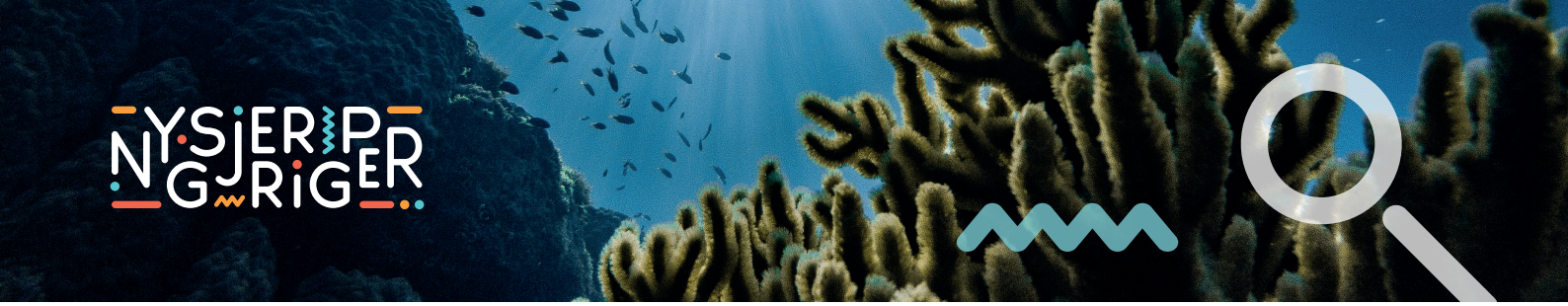

+ + = ?

Kva er talet?

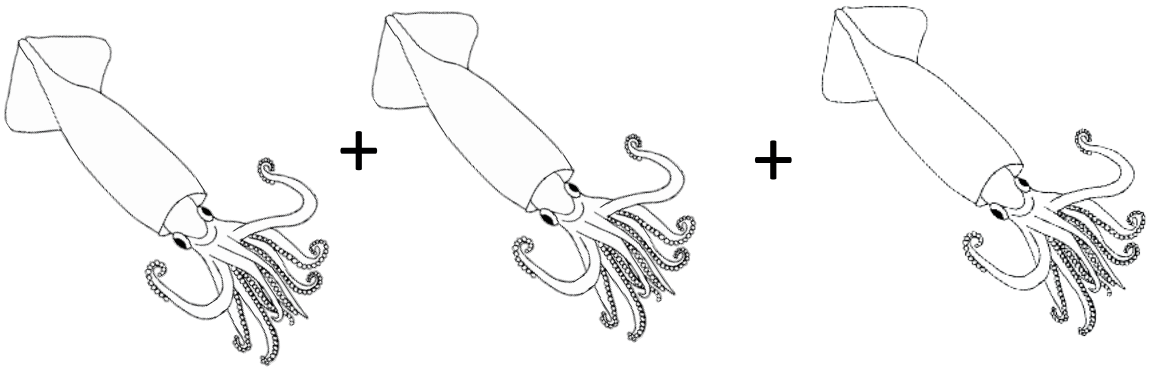

= 27

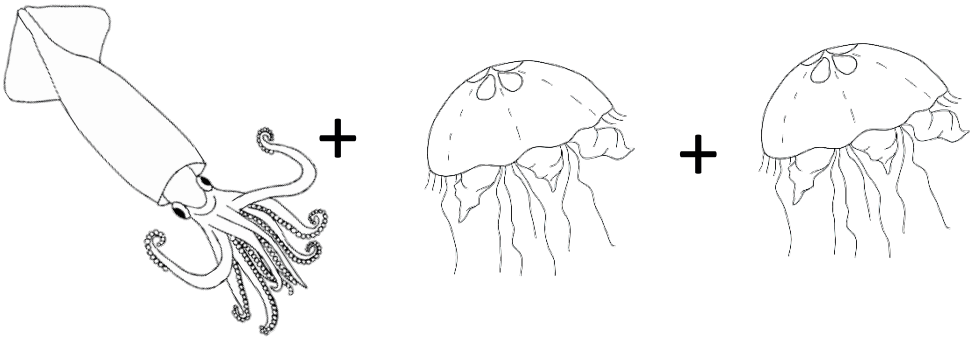

= 19

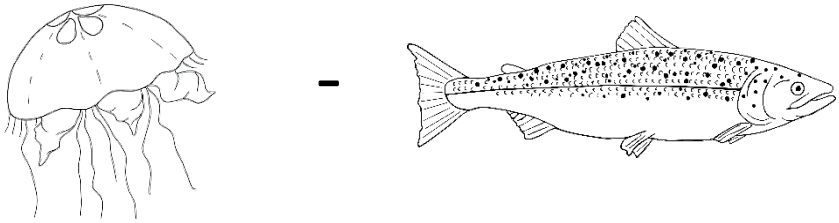

= 1

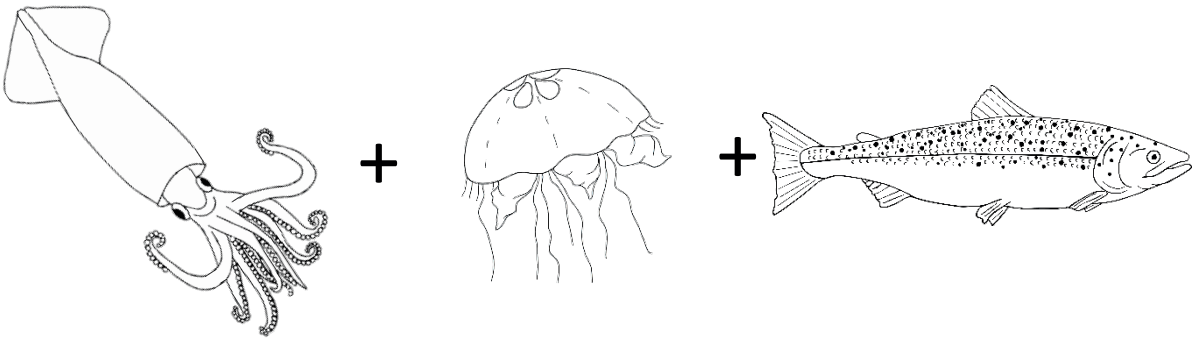

= ?

Kva er talet?

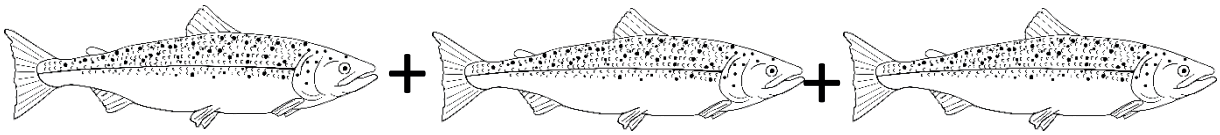

= 60

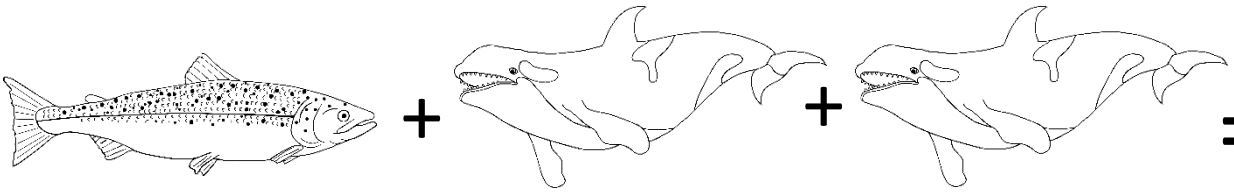

= 26

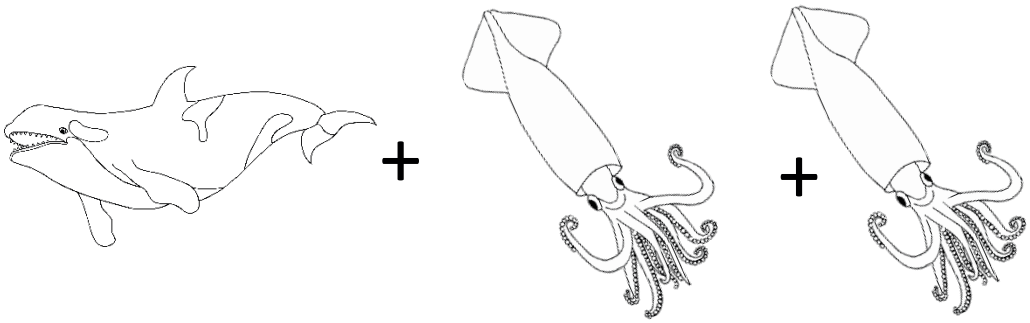

= 7

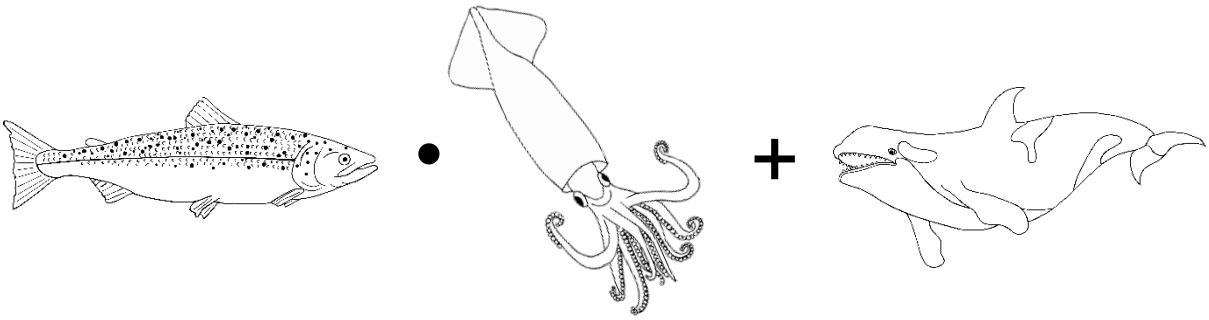

= ?

Forskingsrådet

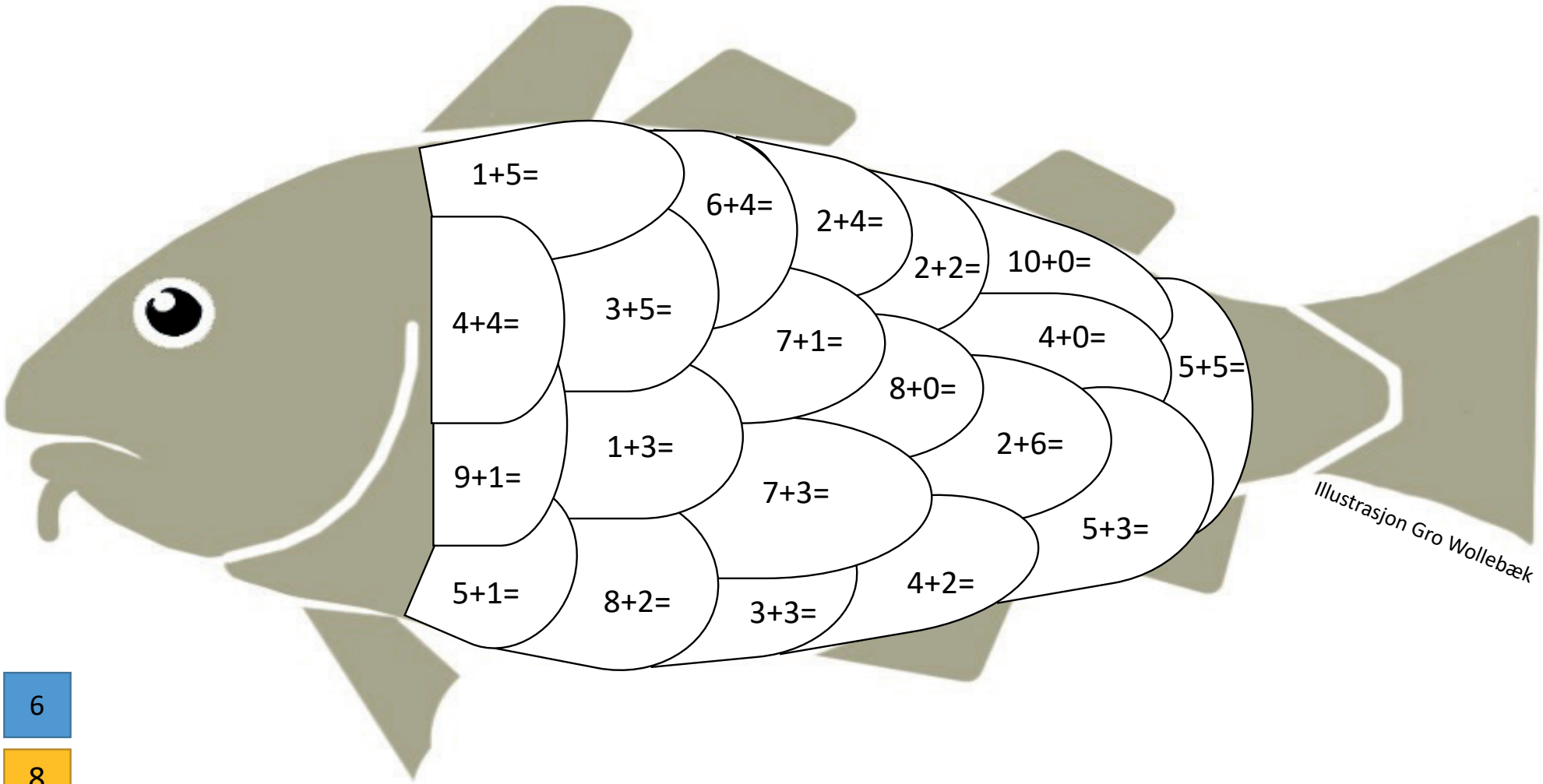

6

8

10

4

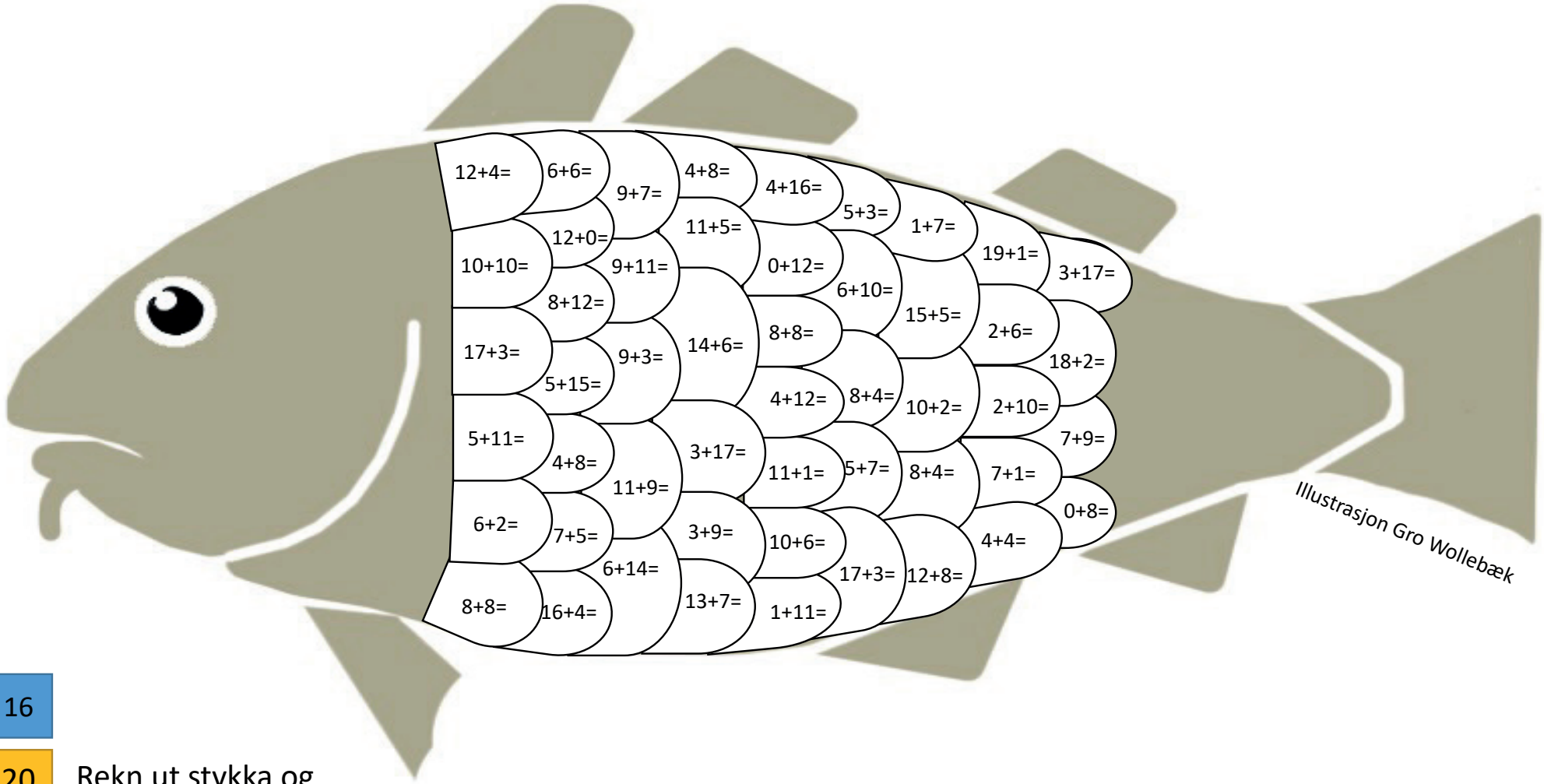

Rekn ut stykka og fargelegg rutene med rett farge

Illustrasjon Gro Wollebæk

16

20

12

8

Rekn ut stykka og fargelegg rutene med rett farge